Caleidoscopios poliédricos

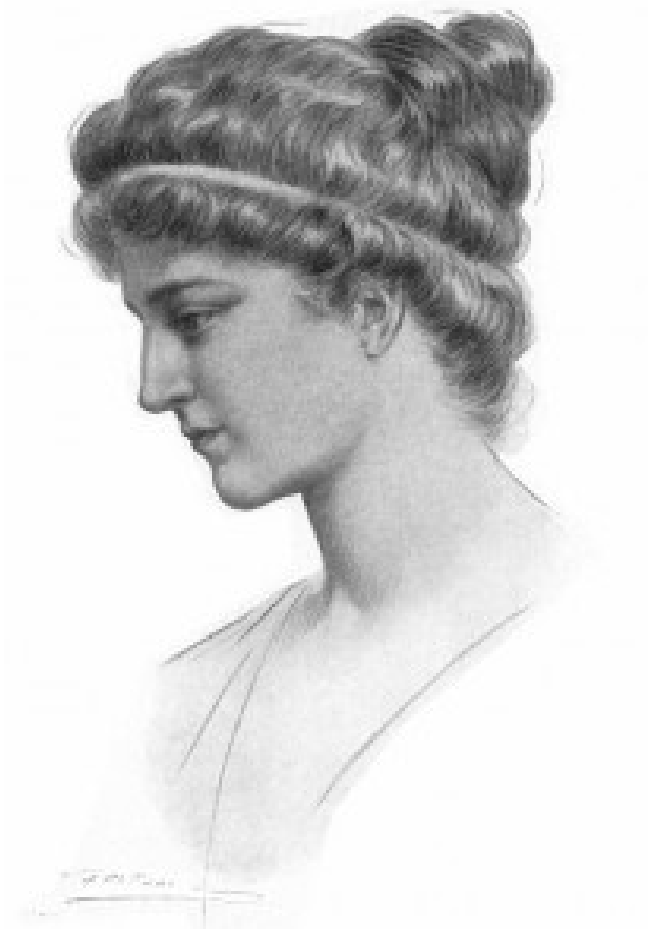

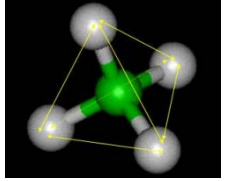
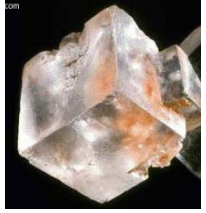
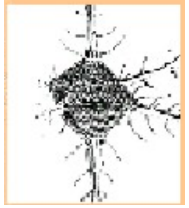
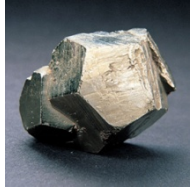
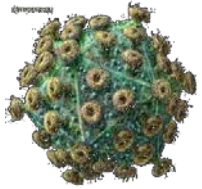
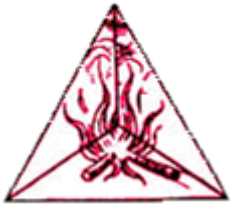
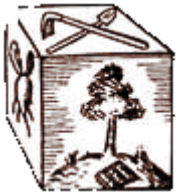
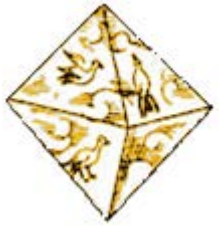
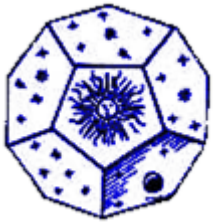
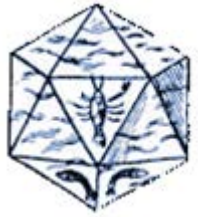

Sólidos Platónicos	Tetraedro	Hexaedro, Cubo	Octaedro	Dodecaedro	Icosaedro
Número de caras	4 (t)	6 (c)	8 (t)	12 (p)	20 (t)
Número de vértices	4	8	6	20	12
Número de aristas	6	12	12	30	30
Ángulo diedro	70° 32’	90°	109° 28’	116° 34’	138° 11’
Angulo en las caras del caleidoscopio	109º 28’	70º 32’	90º	41º 49’	63º 26’
Arista lateral del caleidoscopio	$(a\sqrt{6})/4$	$(a\sqrt{3})/2$	$(a\sqrt{2})/2$	$(a\sqrt{18+6\sqrt{5}})/4$	$(a\sqrt{10+2\sqrt{5}})/4$

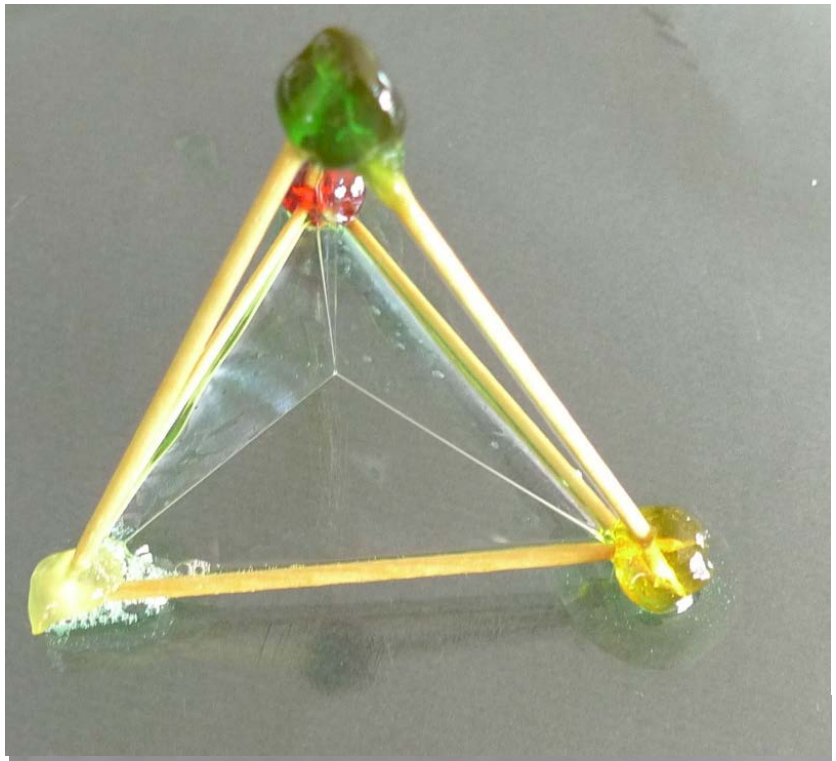

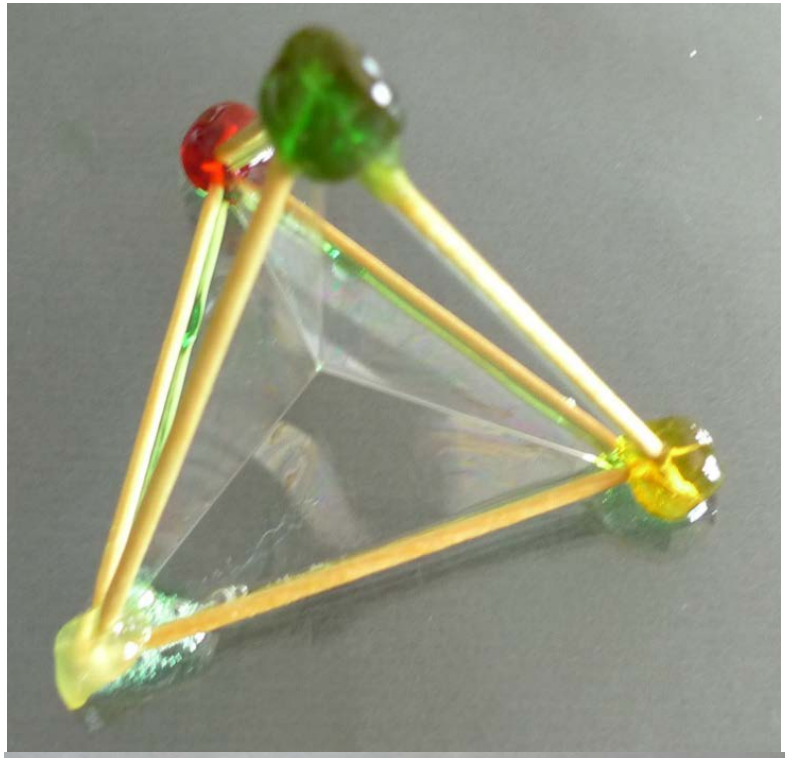

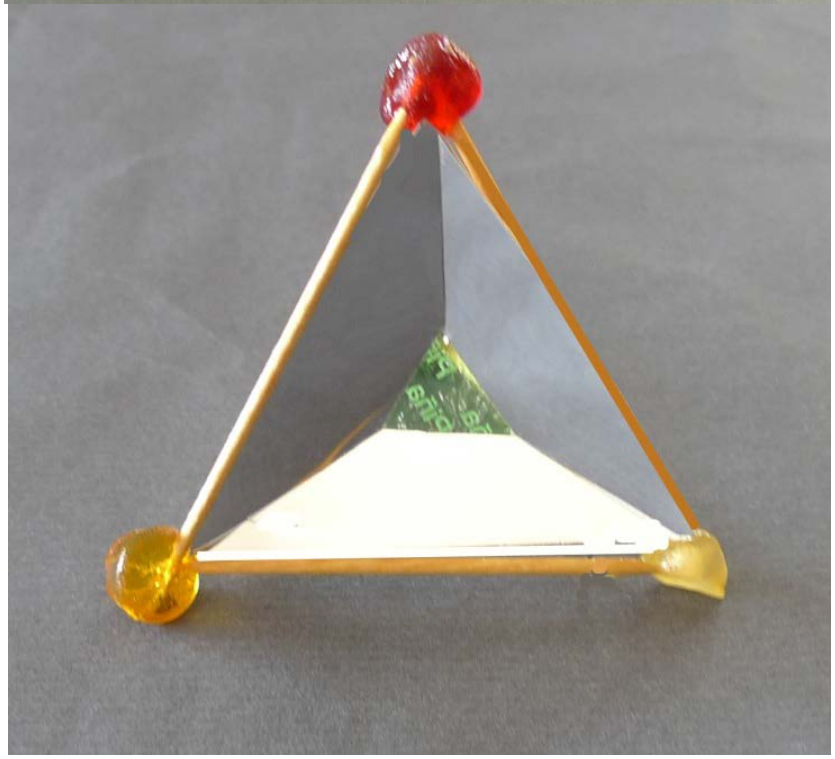

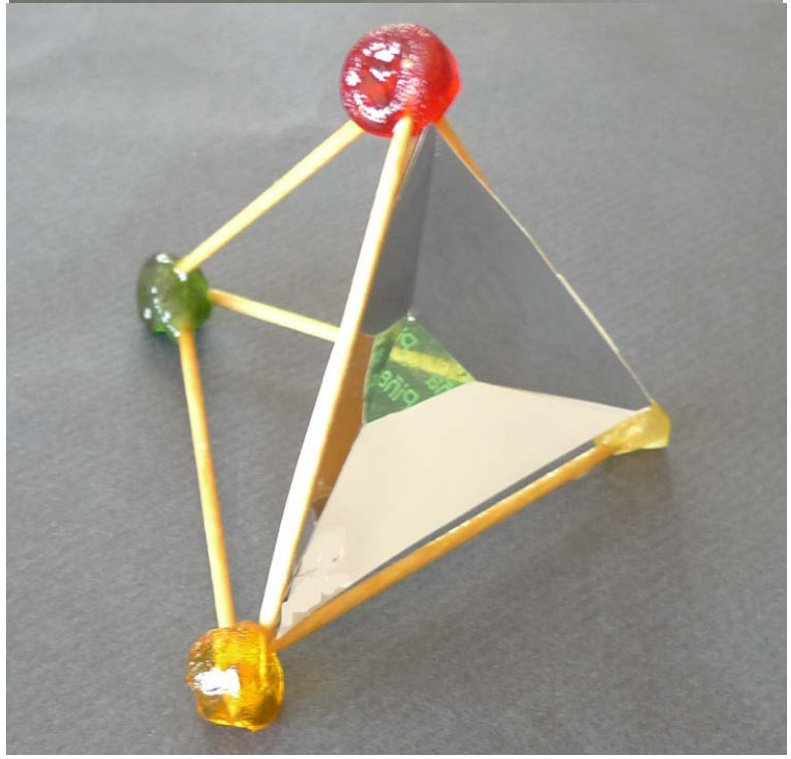

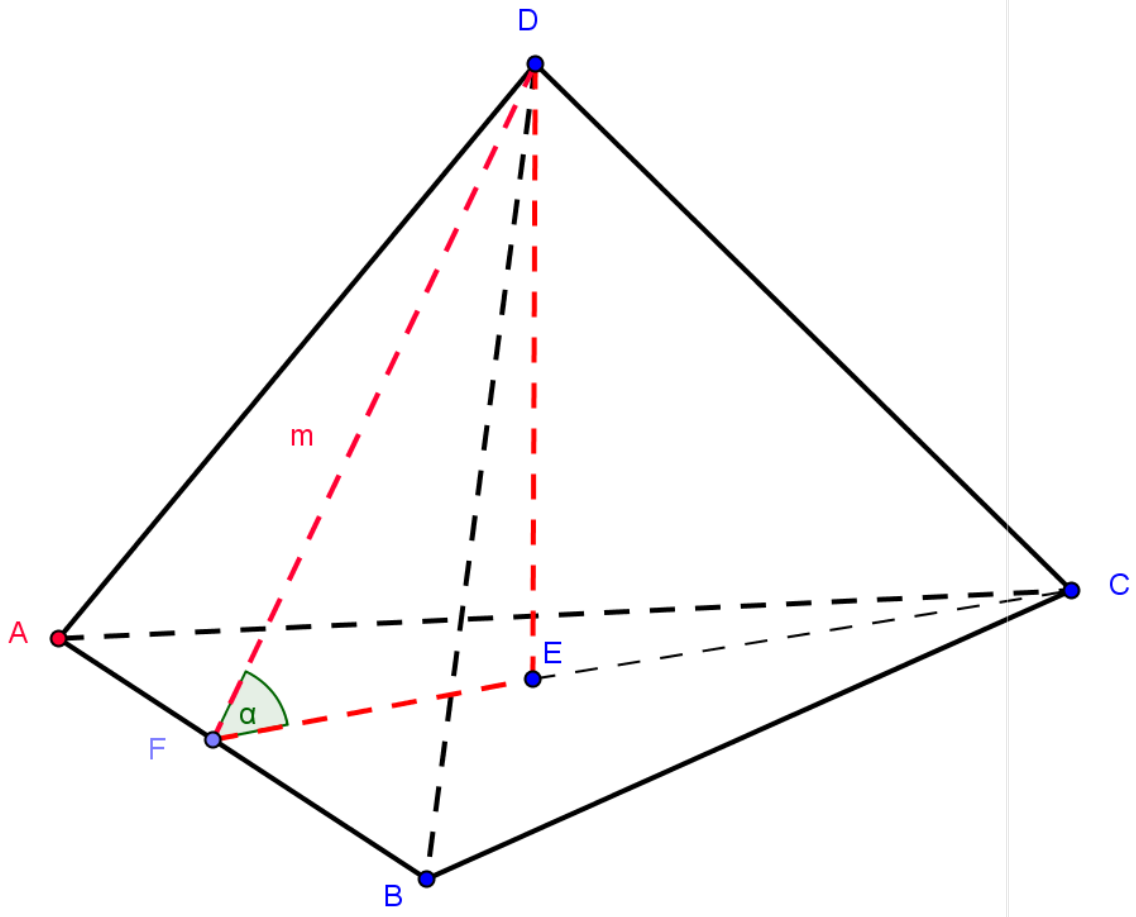

FC es la mediana de ACB

E es su baricentro

EC mide 2/3 de FC que mide igual que FD=m

FE mide 1/3

DFE es un triángulo rectángulo en E

luego

cos (α) = (m/3)/m

es decir cos (α) = 1/3

por lo que

α = 70º 32'

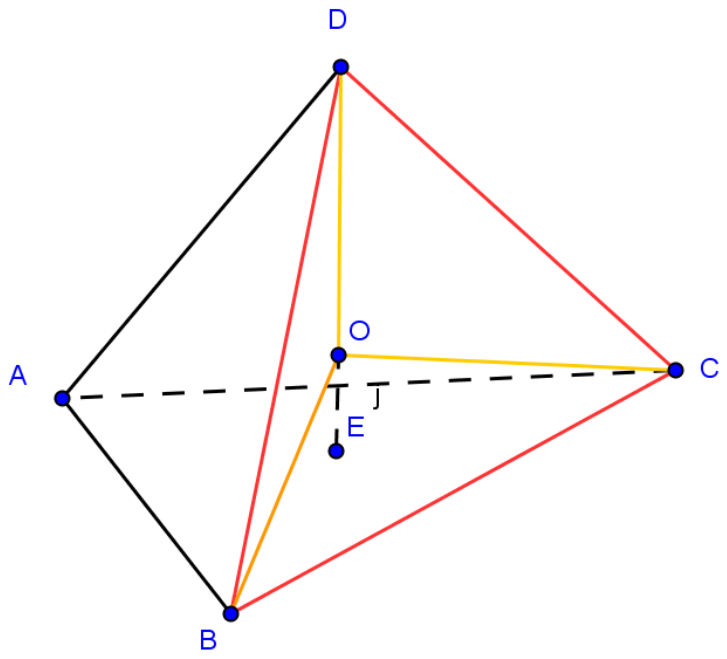

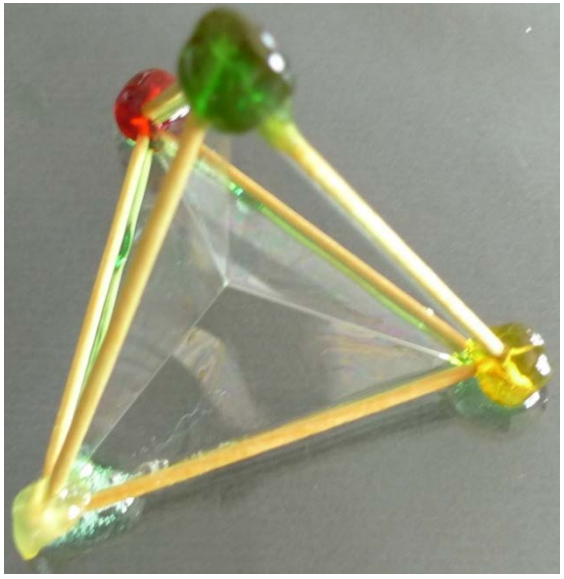

Podemos descomponer el tetraedro ABCD

en cuatro pirámides iguales a BCDO,

como las que vimos en película jabonosa

hace tres semanas.

De ello se desprende que

dado que tienen la misma base y 1/4 del volumen

la altura de cada piráide OE

será 1/4 de la altura DE del tetraedro $\overline{OE} = \frac{1}{3}\overline{DE}$

y la arista lateral de cada pirámide

medirá el resto, es decir 3/4 de la altura del tetraedro $\overline{OD} = \frac{3}{4}\overline{DE}$

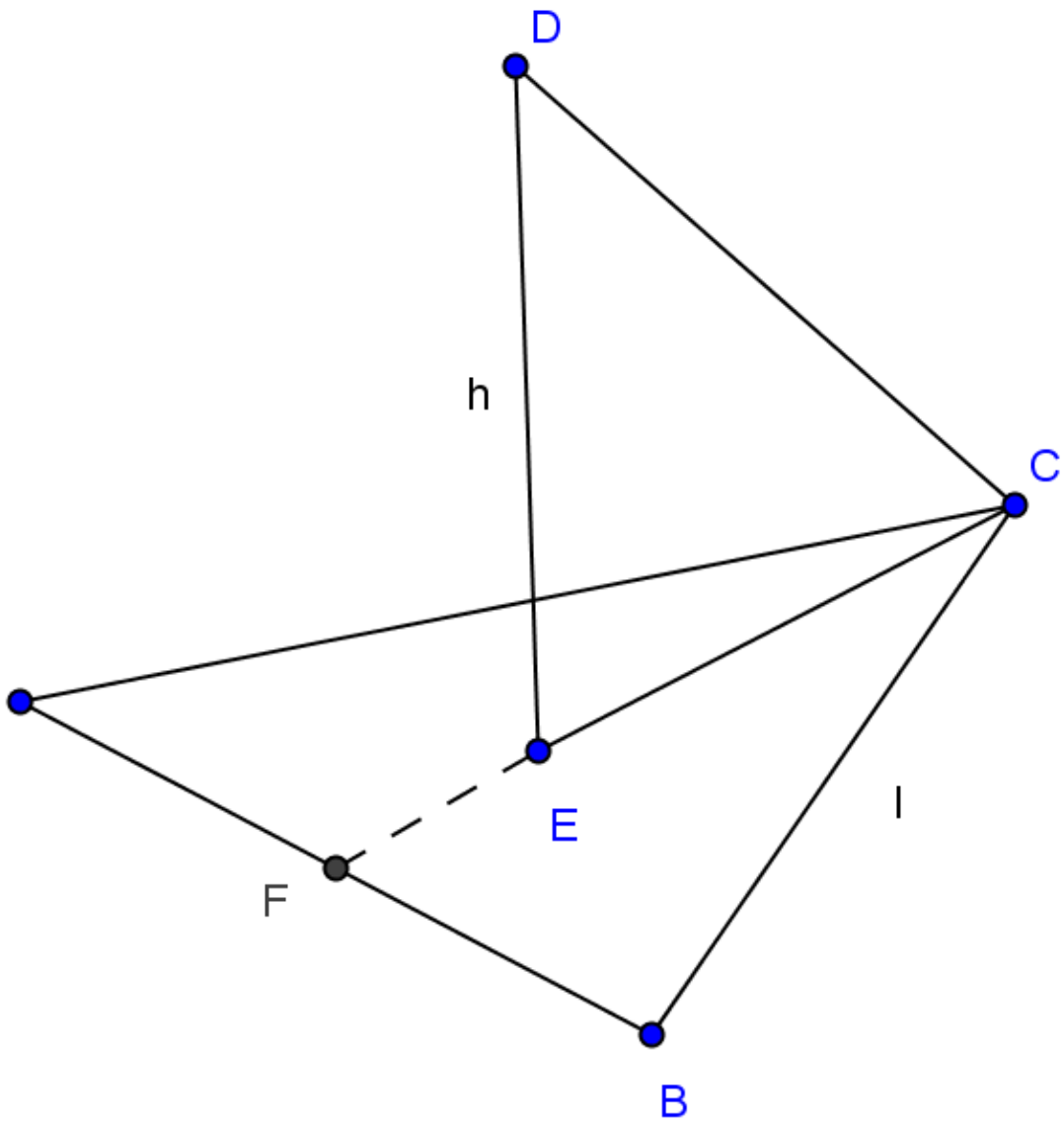

$$l = 1$$

$$\overline{FB} = \frac{1}{2}$$

$$m = \overline{FC} = \sqrt{1 - \frac{1}{4}} = \frac{\sqrt{3}}{2}$$

$$\overline{EC} = \frac{2}{3} m = \frac{\sqrt{3}}{3}$$

$$h = \sqrt{1 - \left(\frac{\sqrt{3}}{3}\right)^2} = \sqrt{\frac{2}{3}}$$

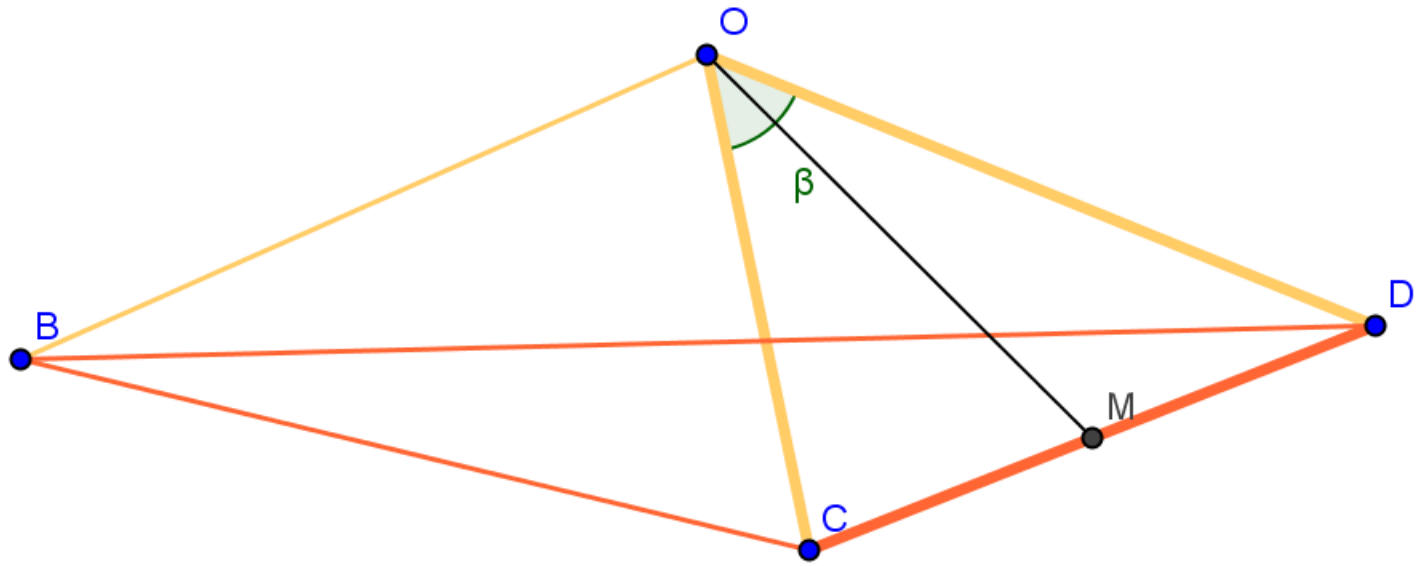

$CD = 1$ $\qquad CM = \frac{1}{2}$ $\qquad OC = \frac{3}{4}h$ $\qquad OC = \frac{3}{4}\sqrt{\frac{2}{3}} = \frac{\sqrt{6}}{4}$

$\operatorname{sen}(\beta/2) = \frac{\frac{1}{2}}{\frac{\sqrt{6}}{4}} = \frac{\sqrt{6}}{3}$ $\qquad \beta = 109º\ 28'$

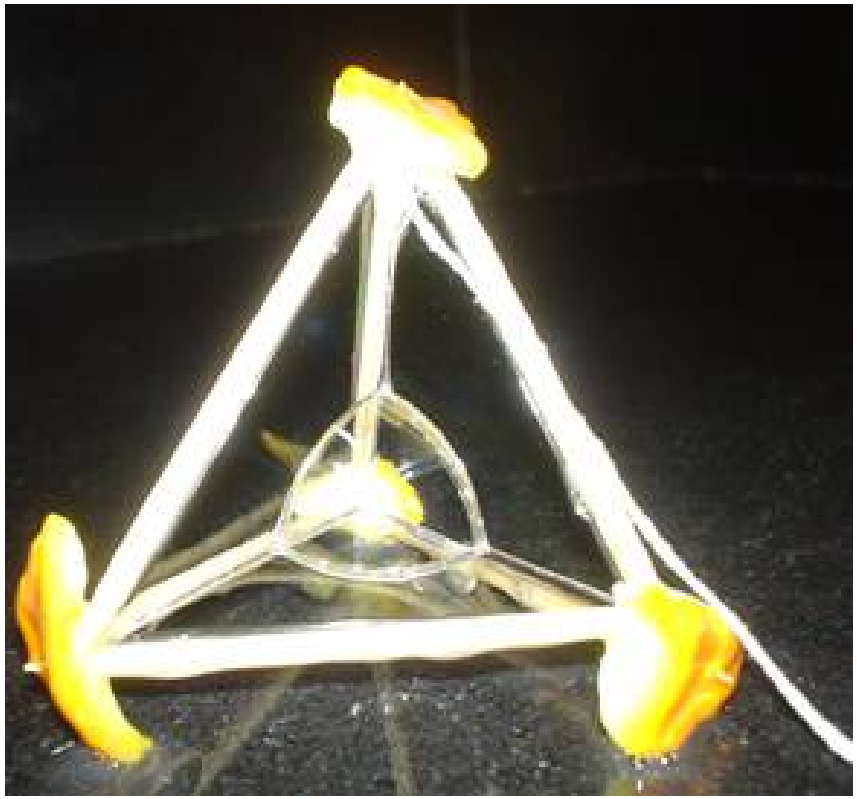

Entonces, el diedro del tetraedro y la cara de su pirámide-caleidoscopio,

son suplementarios pues: $\qquad \alpha + \beta = 70º\ 32' + 109º\ 28' = 180º$

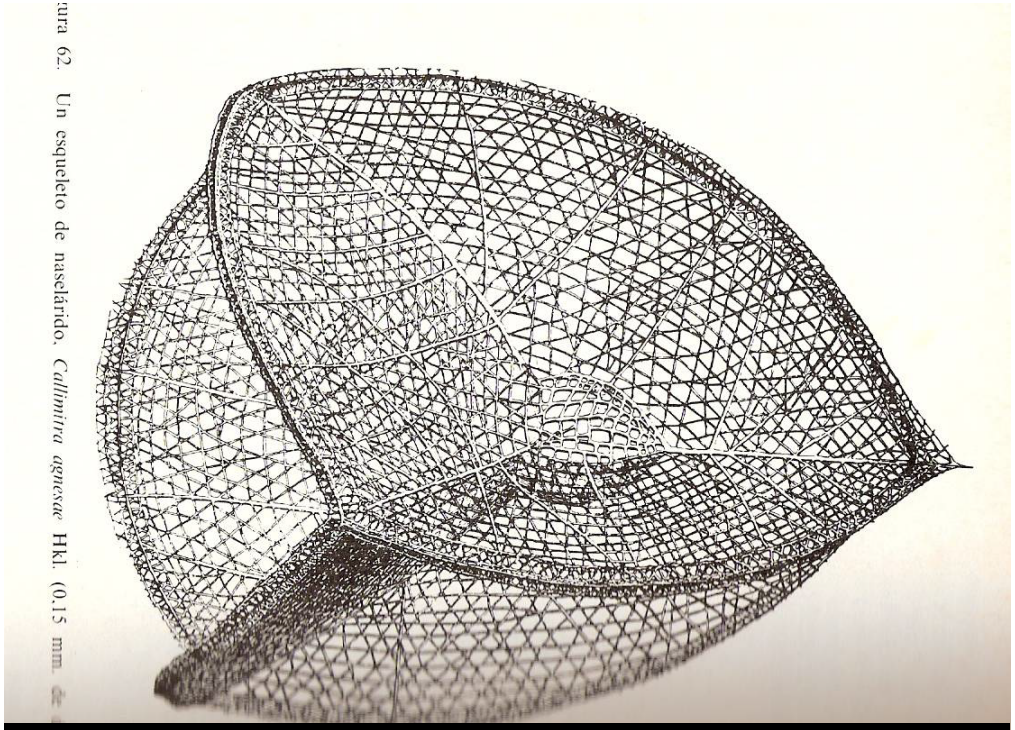

ura 62. Un esqueleto de naselárido, *Callimitra agnesae* Hkl. (0.15 mm. de

Esqueleto de un naserálido

Diedro del cubo = 90º

Cara del espejo del octaedro = 90º

Suplementarios

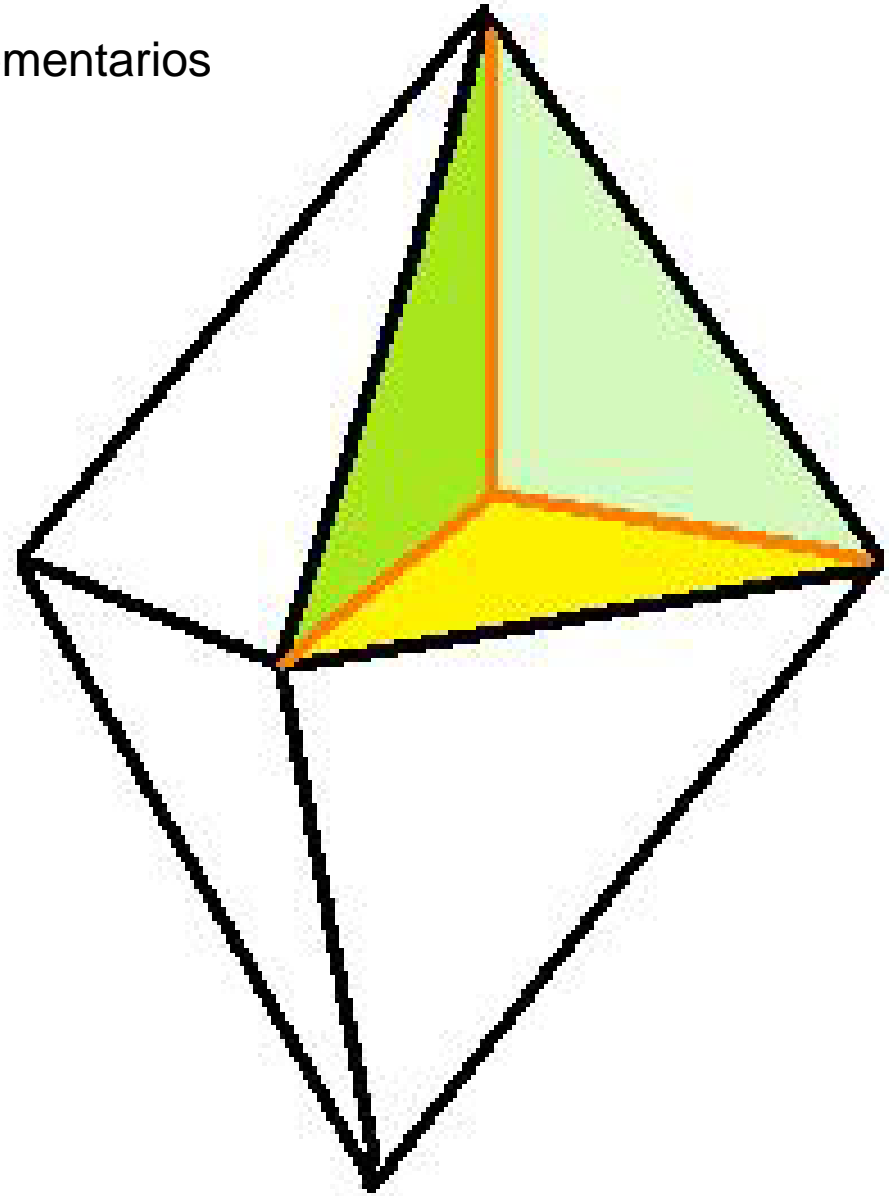

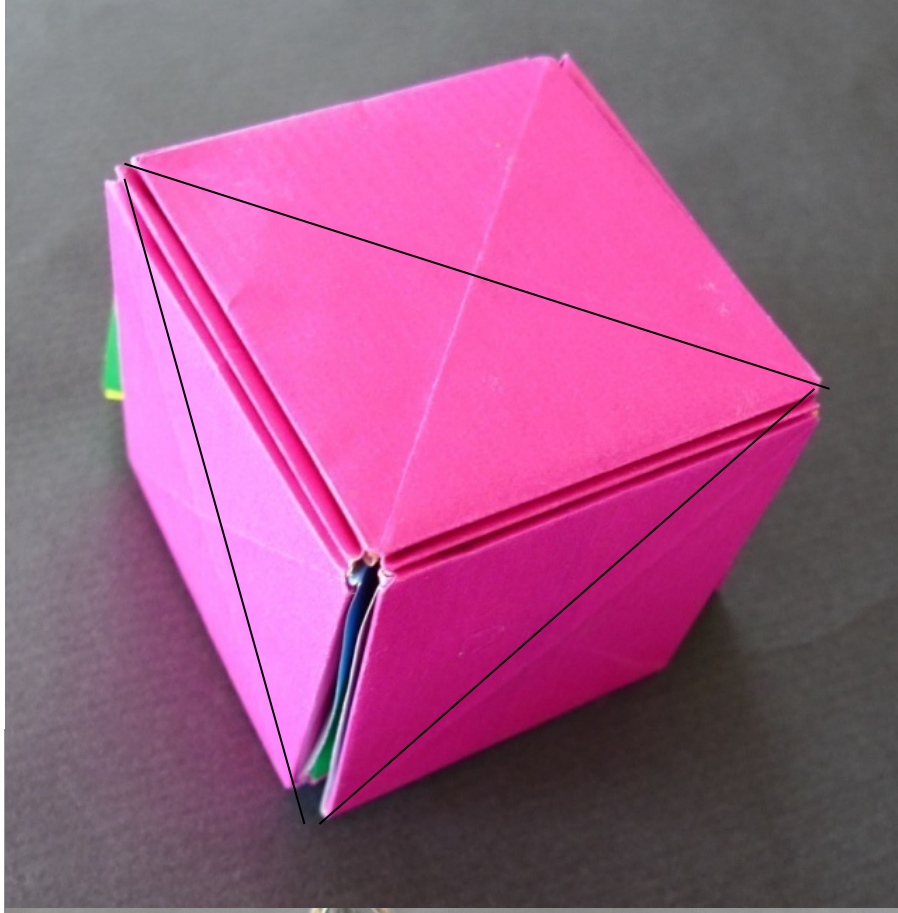

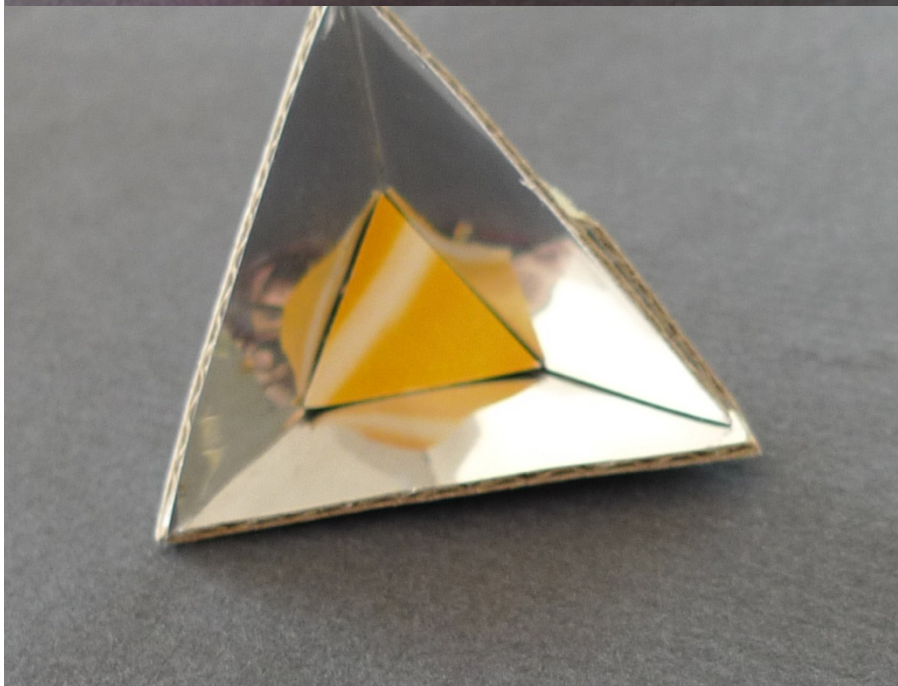

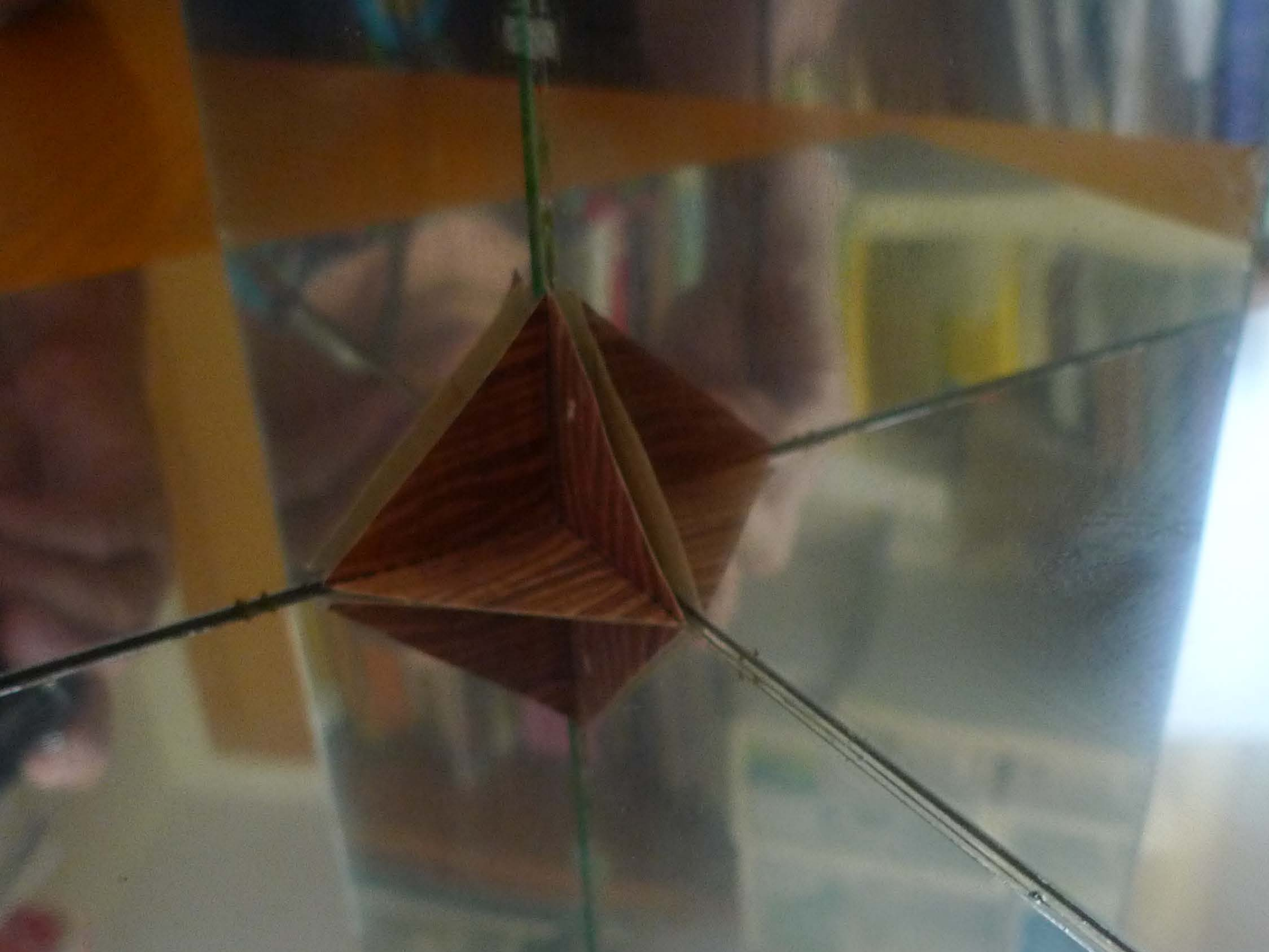

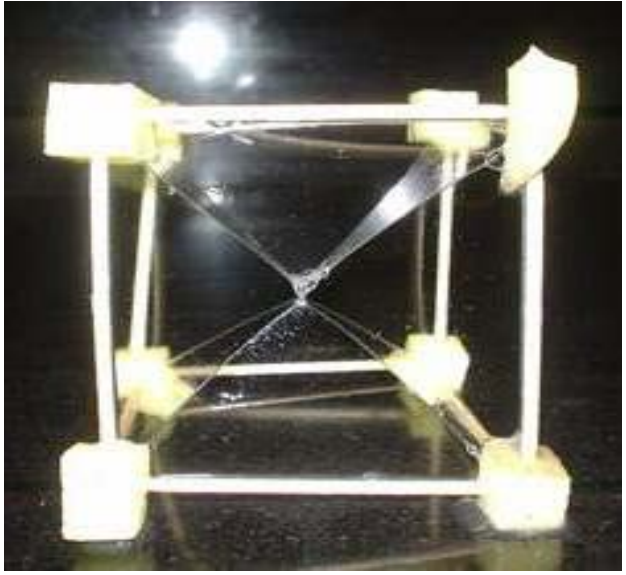

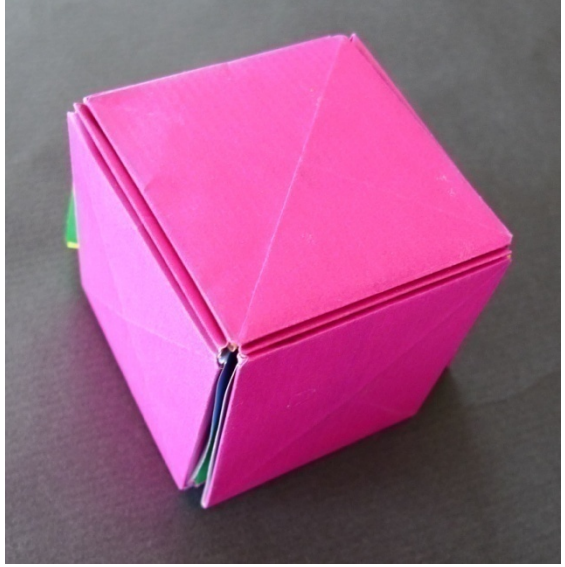

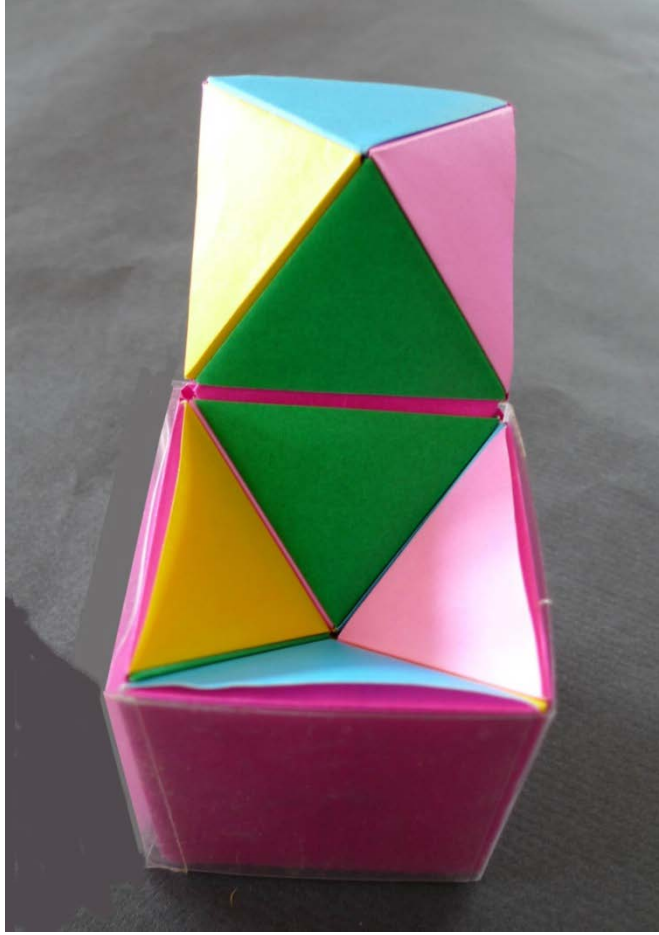

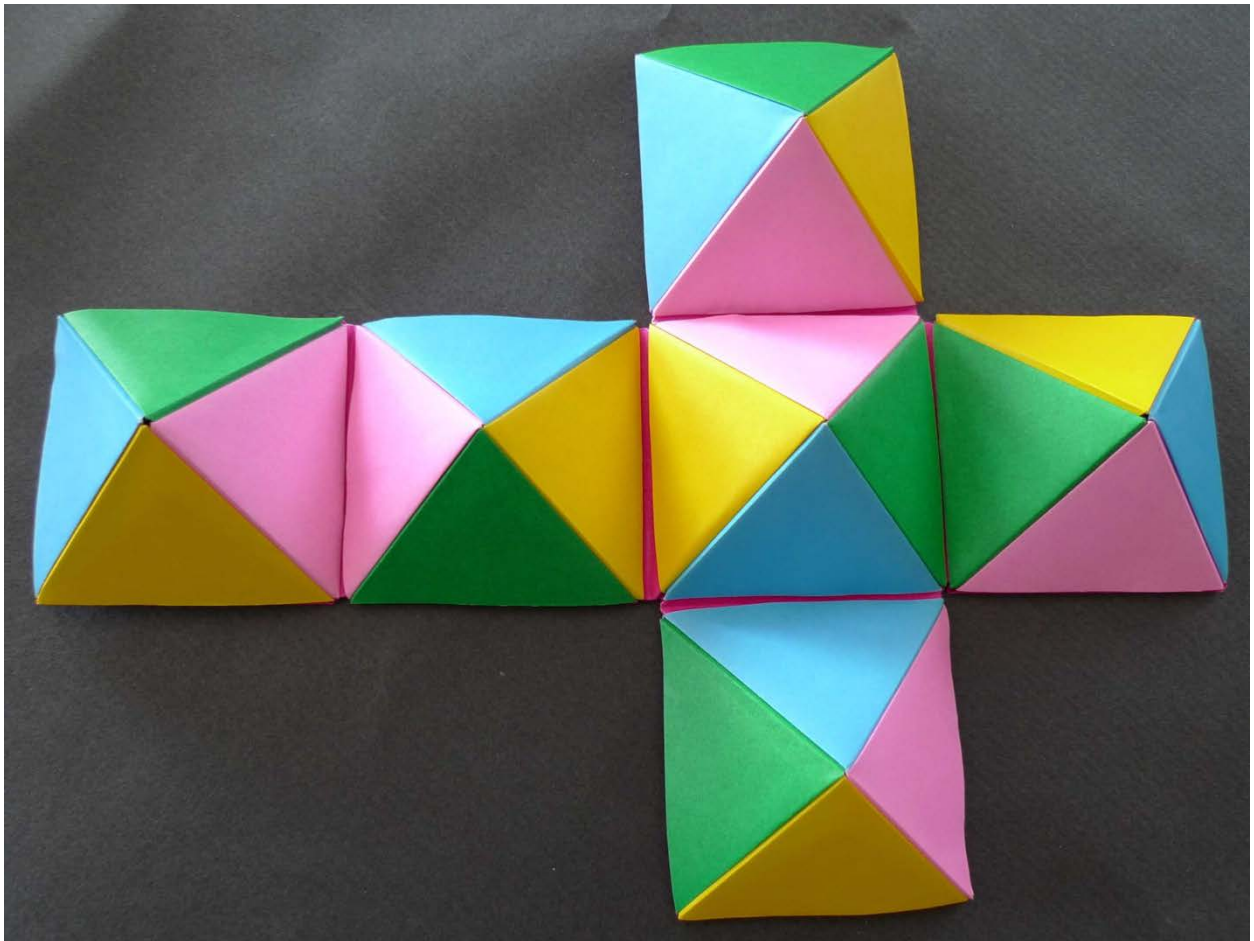

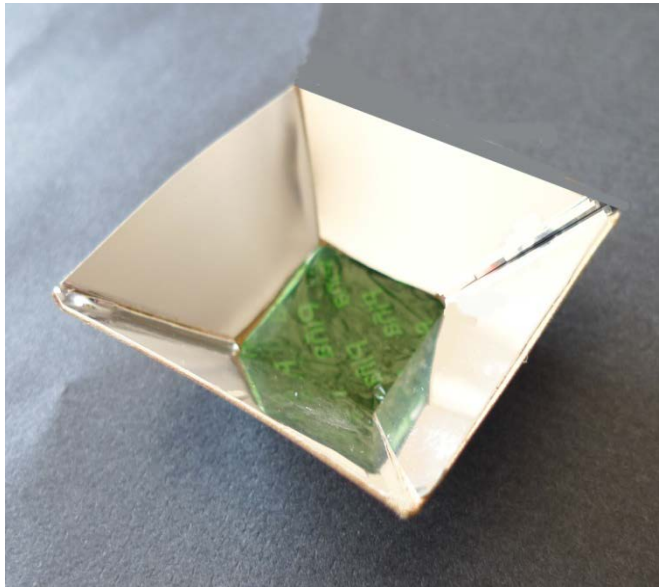

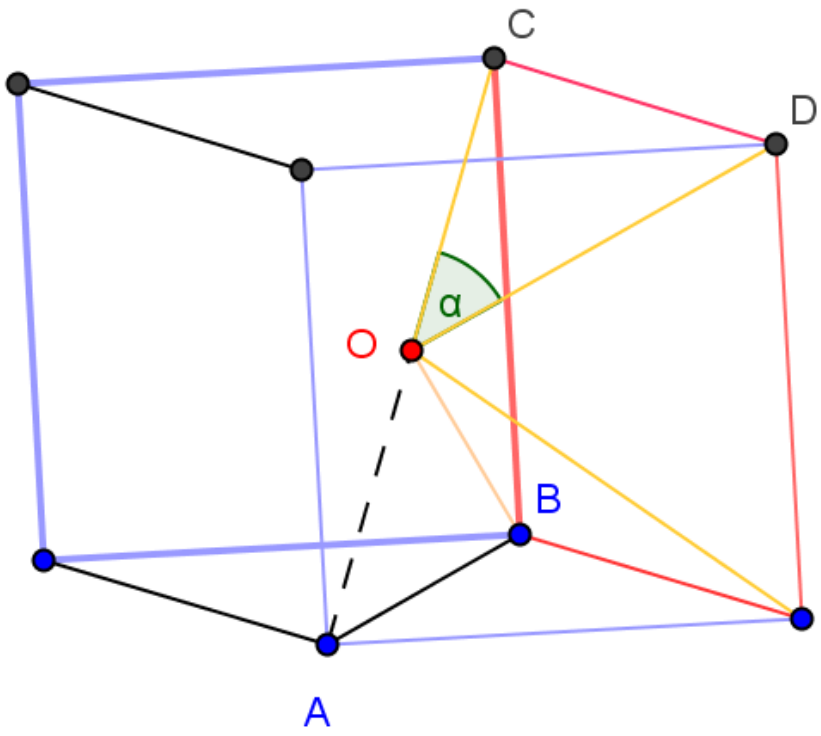

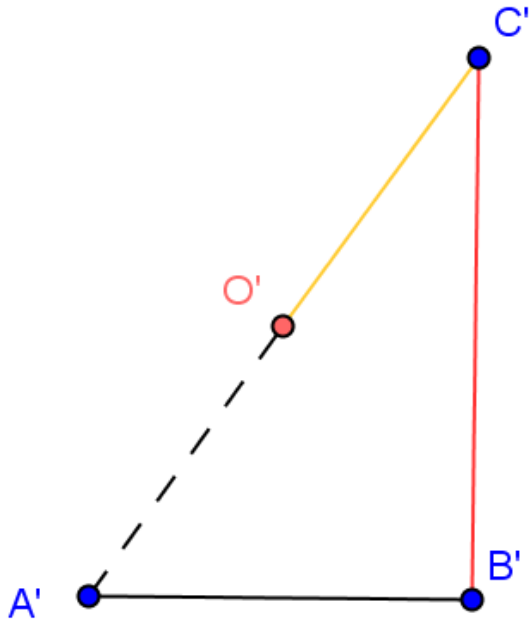

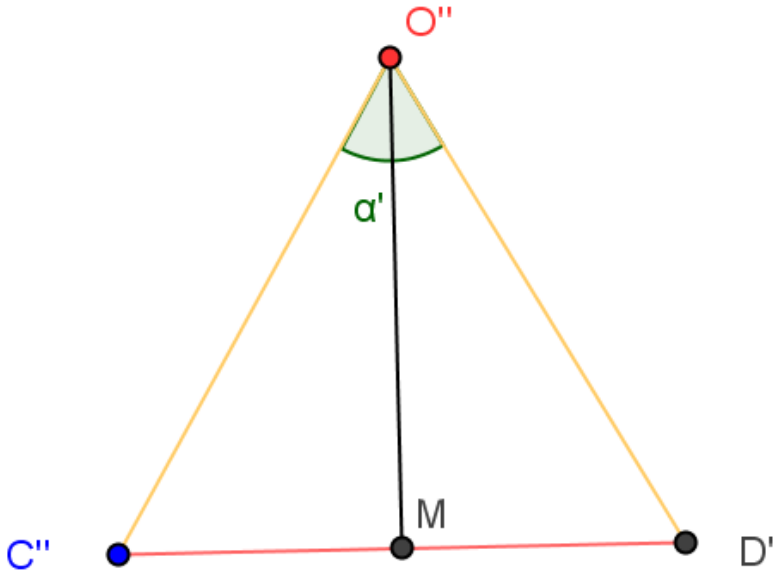

$\overline{CD}=1$ $\quad$ $\overline{CM}=\frac{1}{2}$ $\quad$ $\overline{AB}=\sqrt{1+1}=\sqrt{2}$

$\overline{CO}=(1/2)\overline{AC}=(1/2)\sqrt{1+2}=\frac{\sqrt{3}}{2}$

$\text{sen}(\alpha/2)=\frac{\frac{1}{2}}{\frac{\sqrt{3}}{2}}=\frac{\sqrt{3}}{3}$ $\quad$ $\alpha = 70^{\circ}\ 32'$

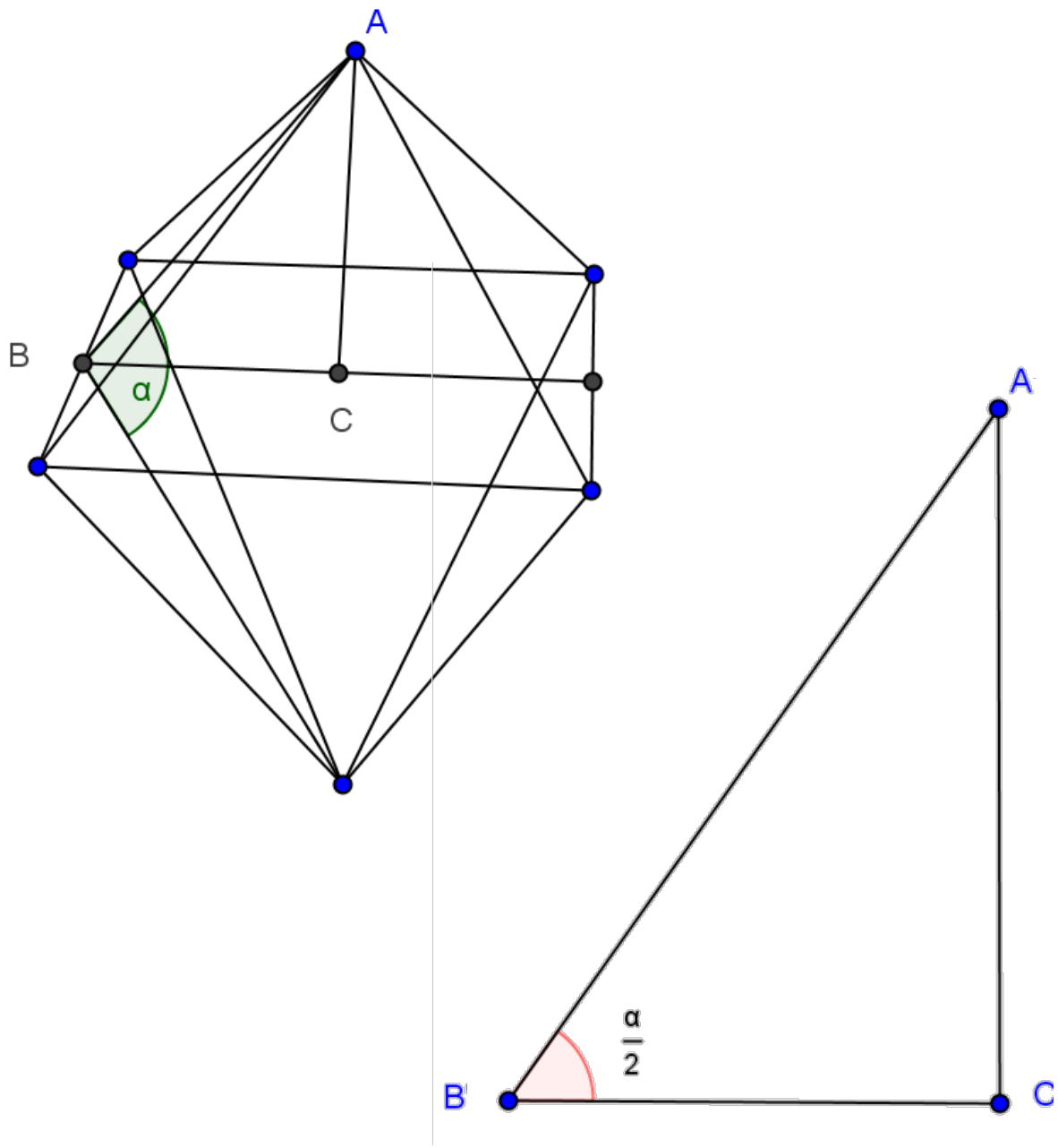

$$\overline{AC} = \frac{\sqrt{2}}{2}$$

$$\overline{BC} = \frac{1}{2}$$

$$\text{tang}(\alpha/2) = \frac{\frac{\sqrt{2}}{2}}{\frac{1}{2}} = \sqrt{2}$$

$$\alpha = 109^{\circ}\ 28'$$

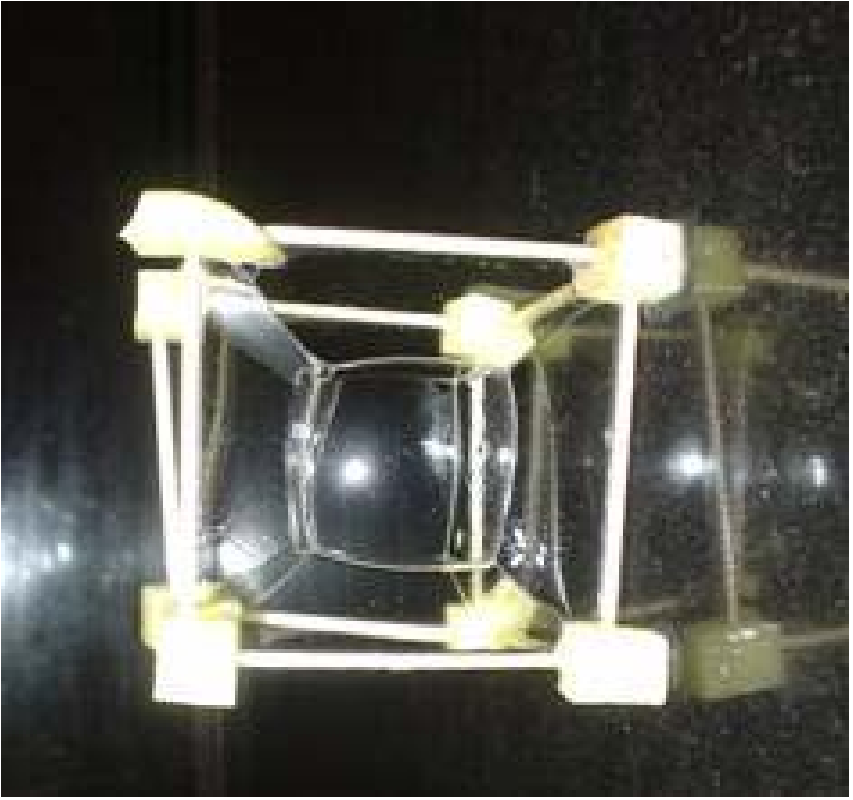

Litocubus geométricus

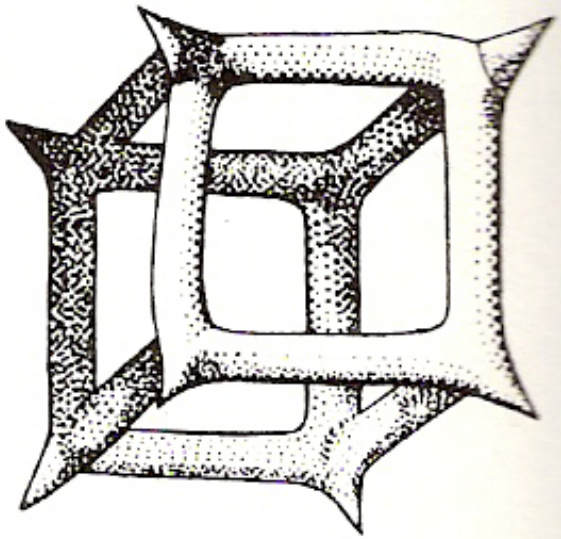

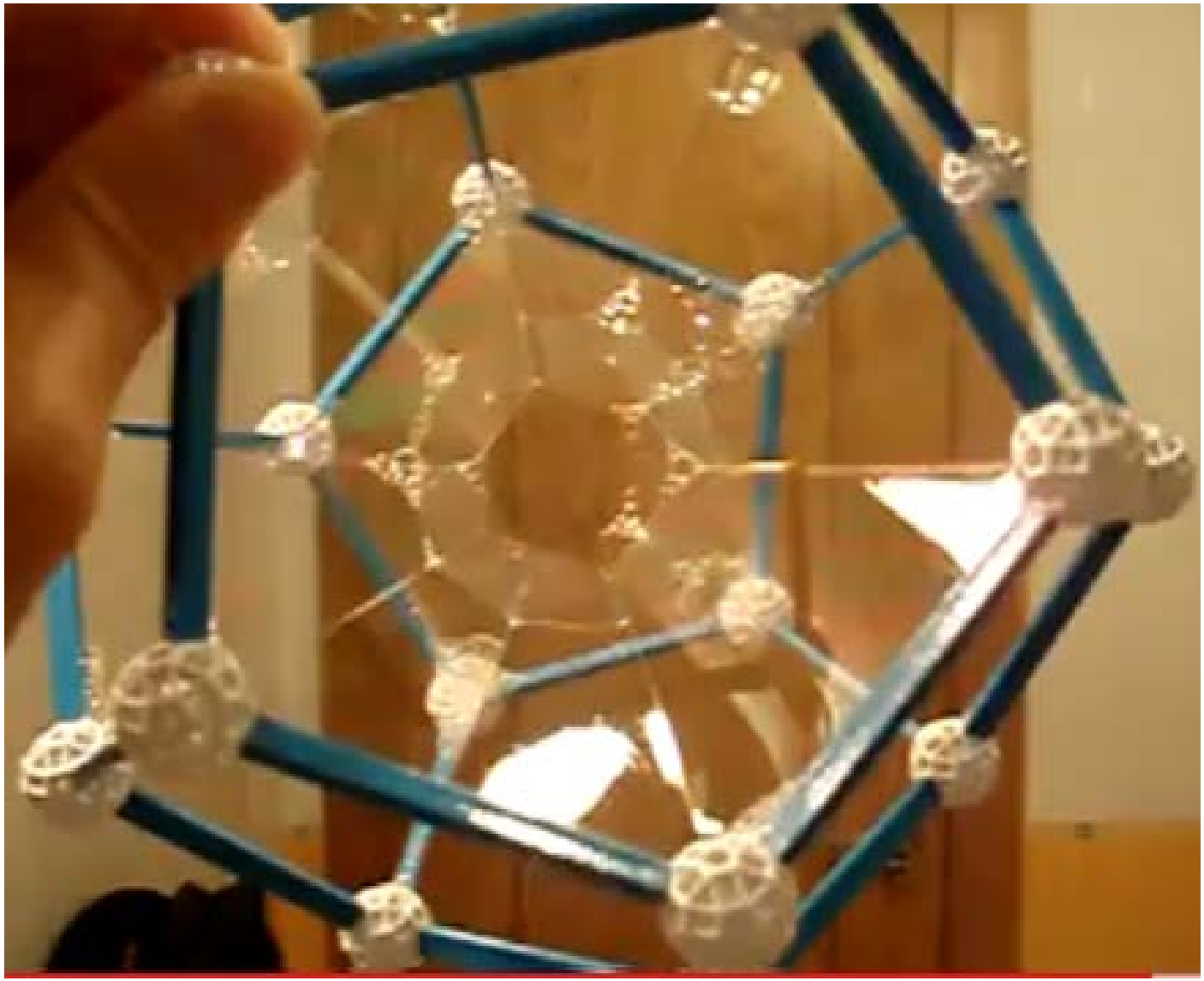

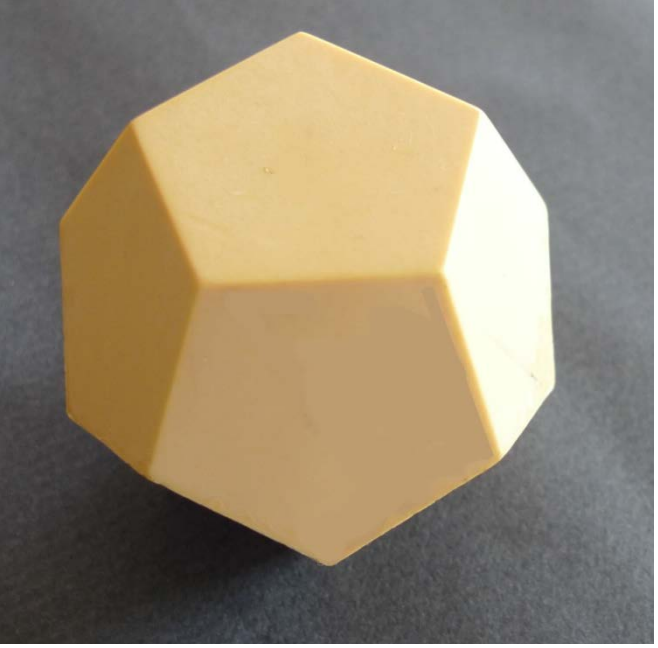

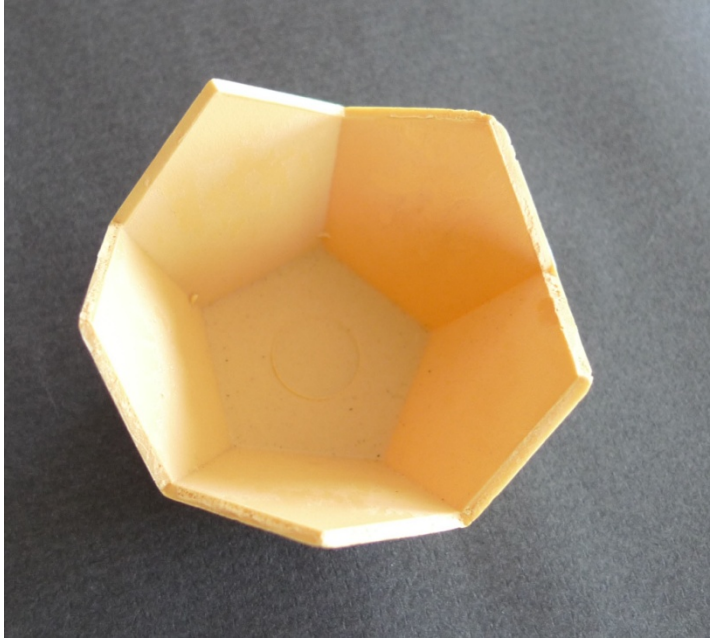

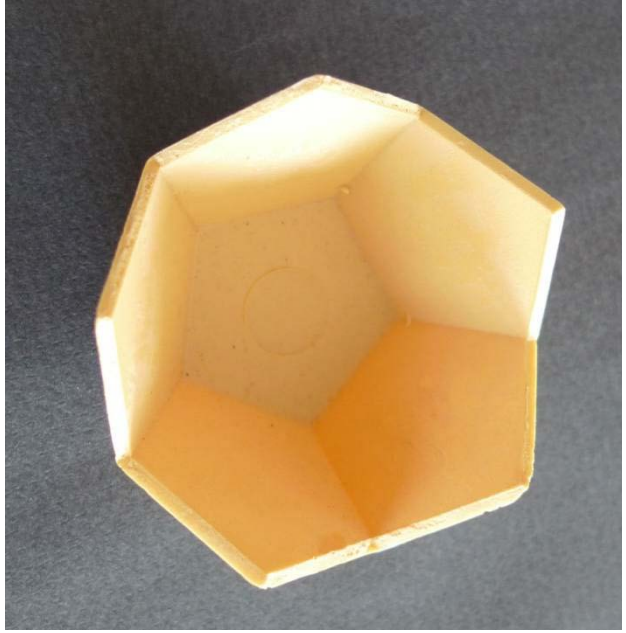

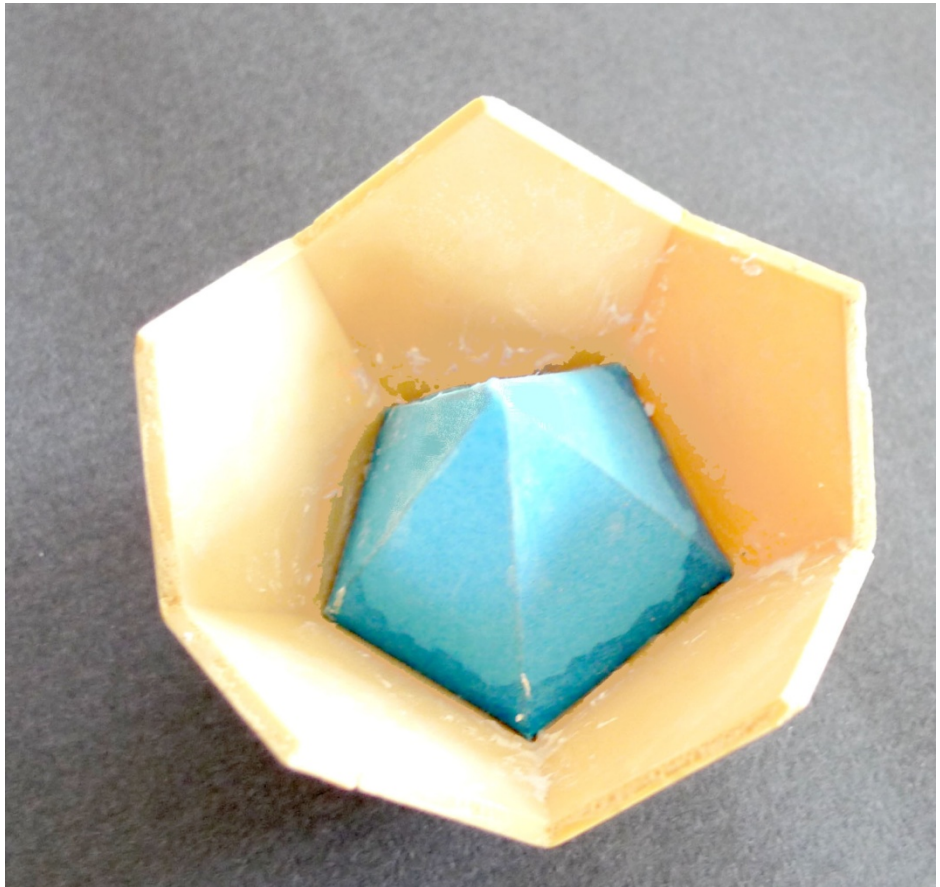

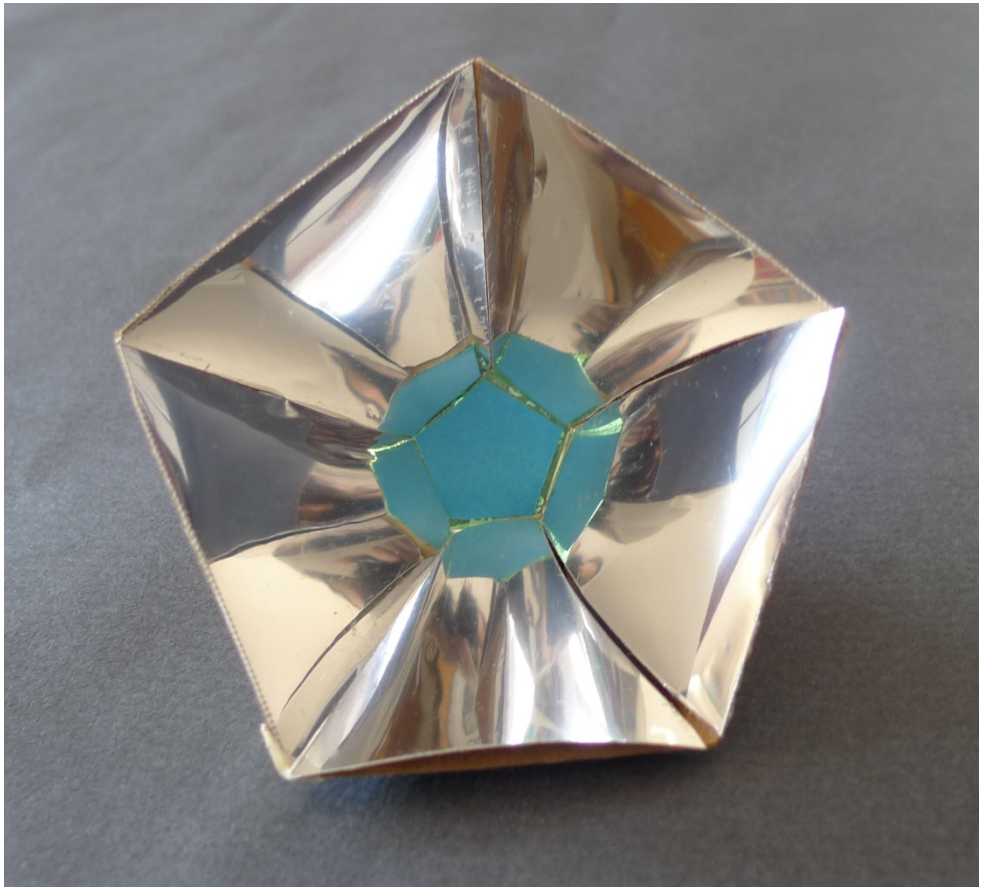

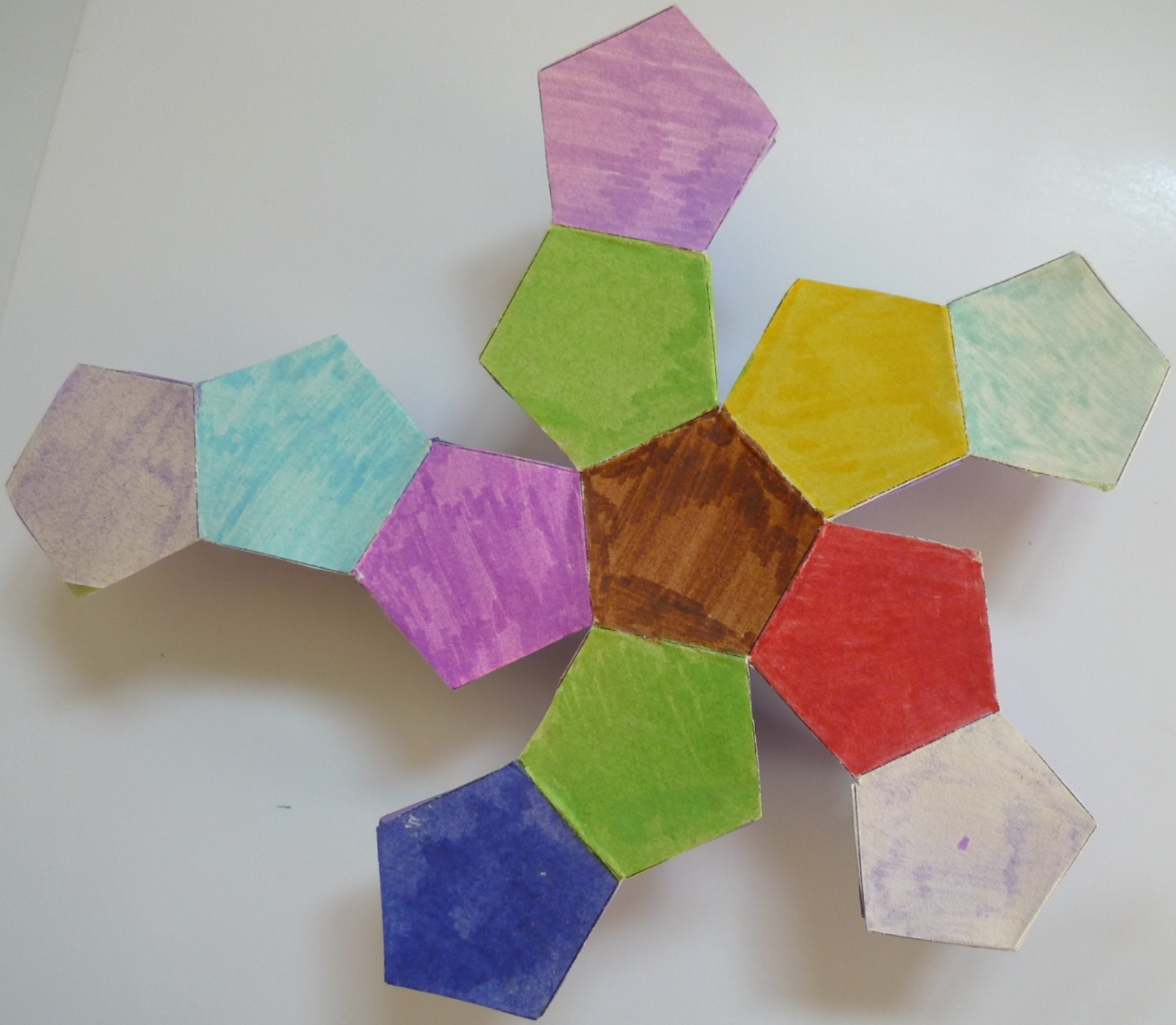

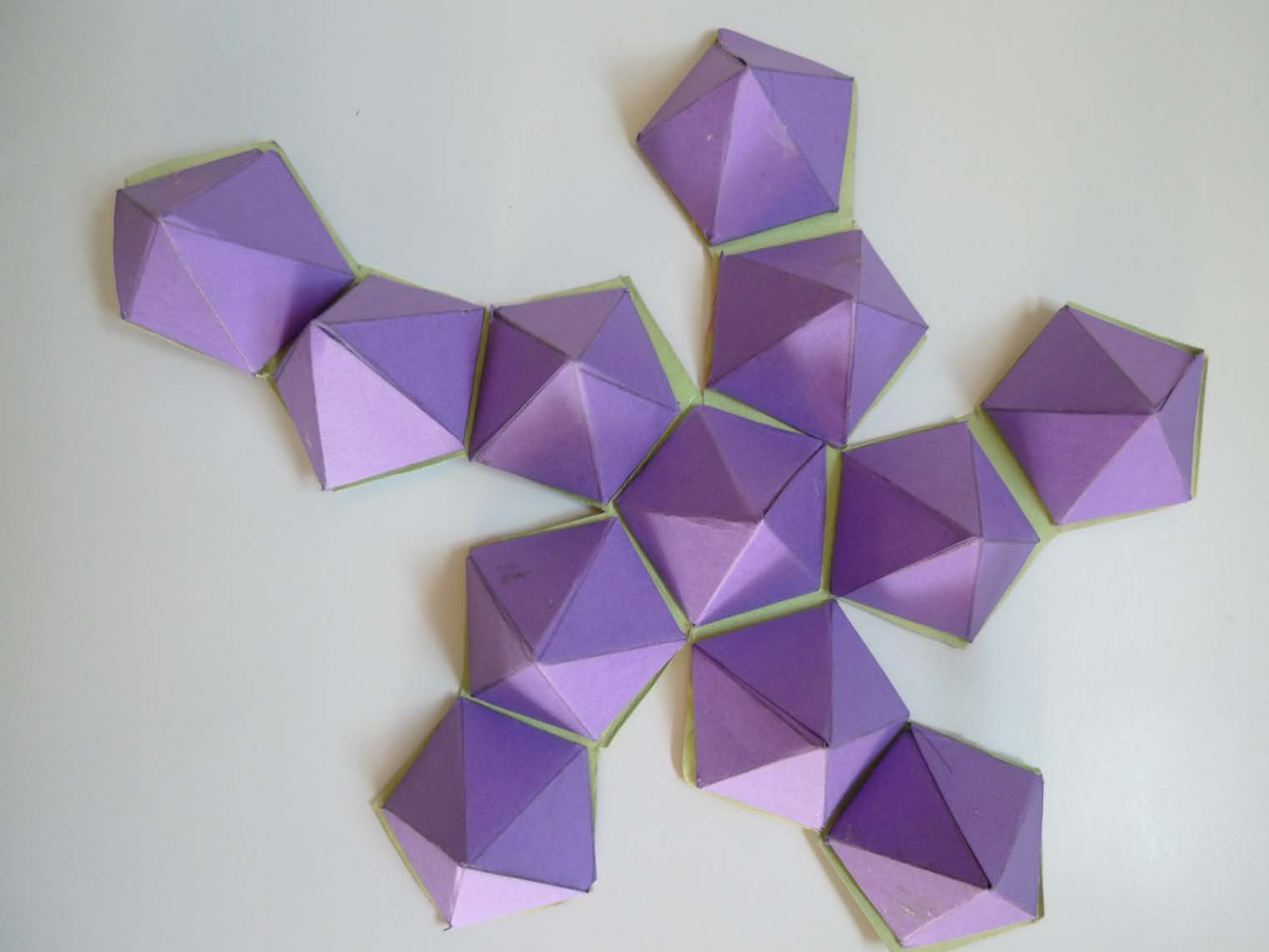

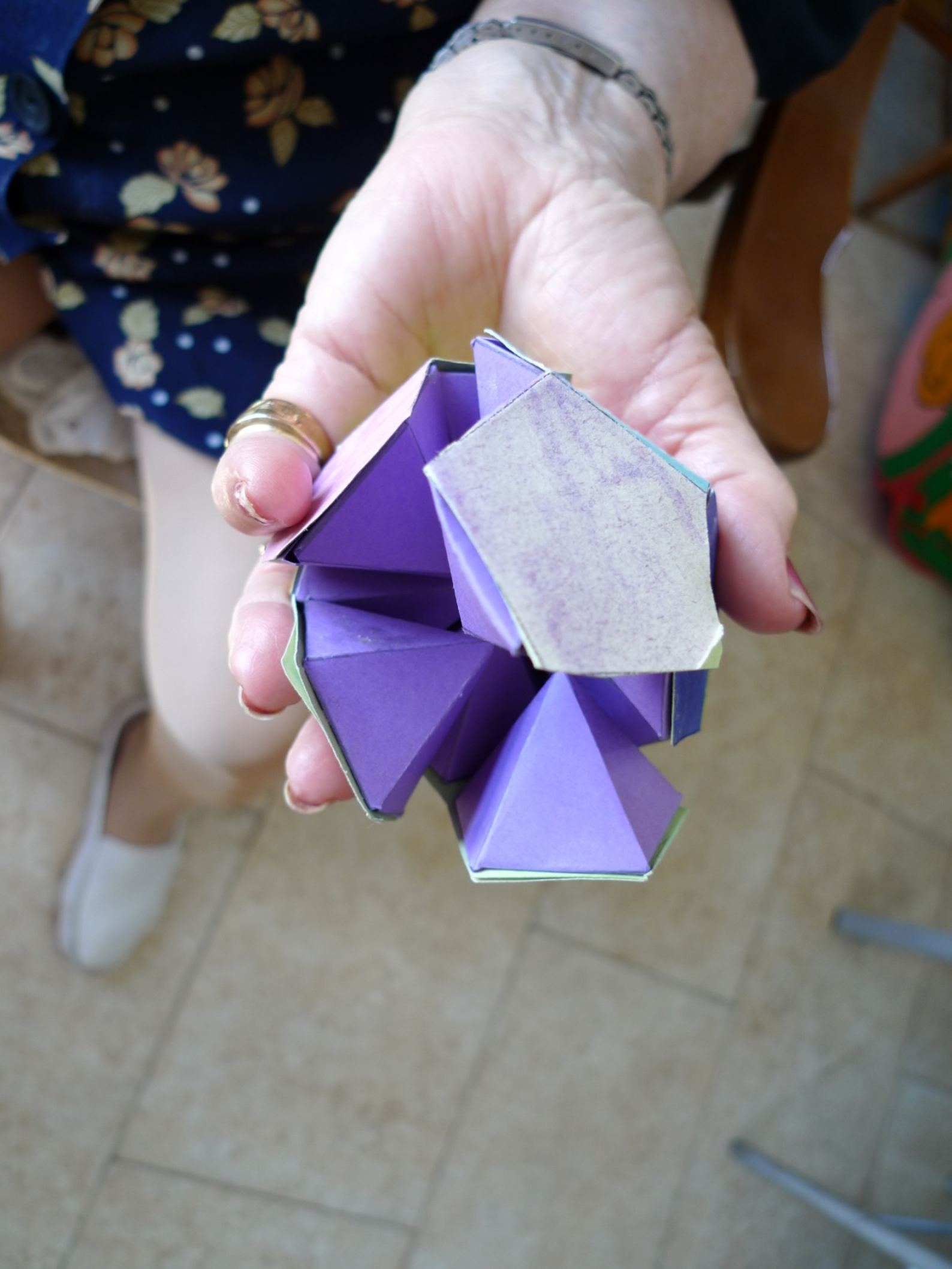

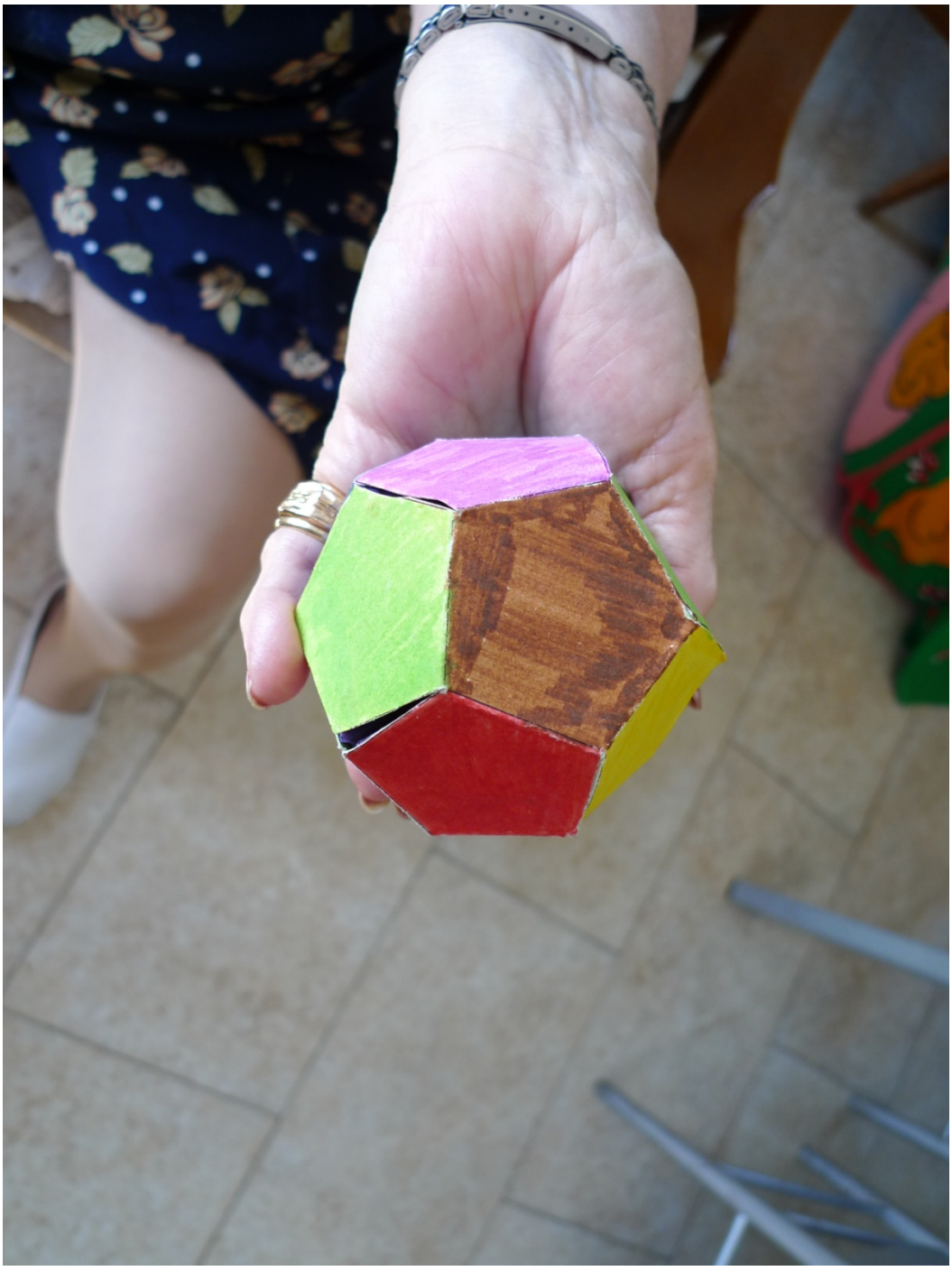

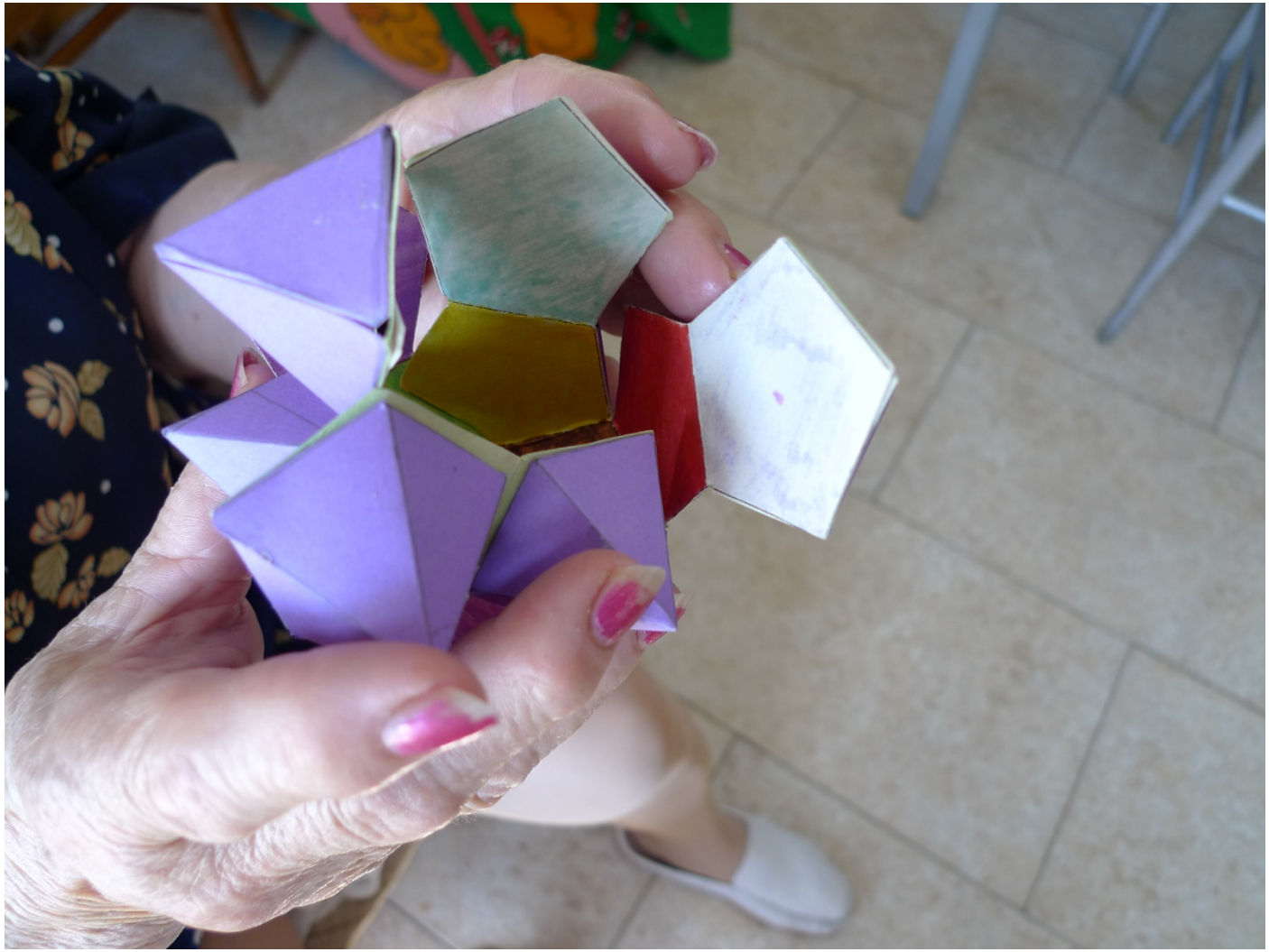

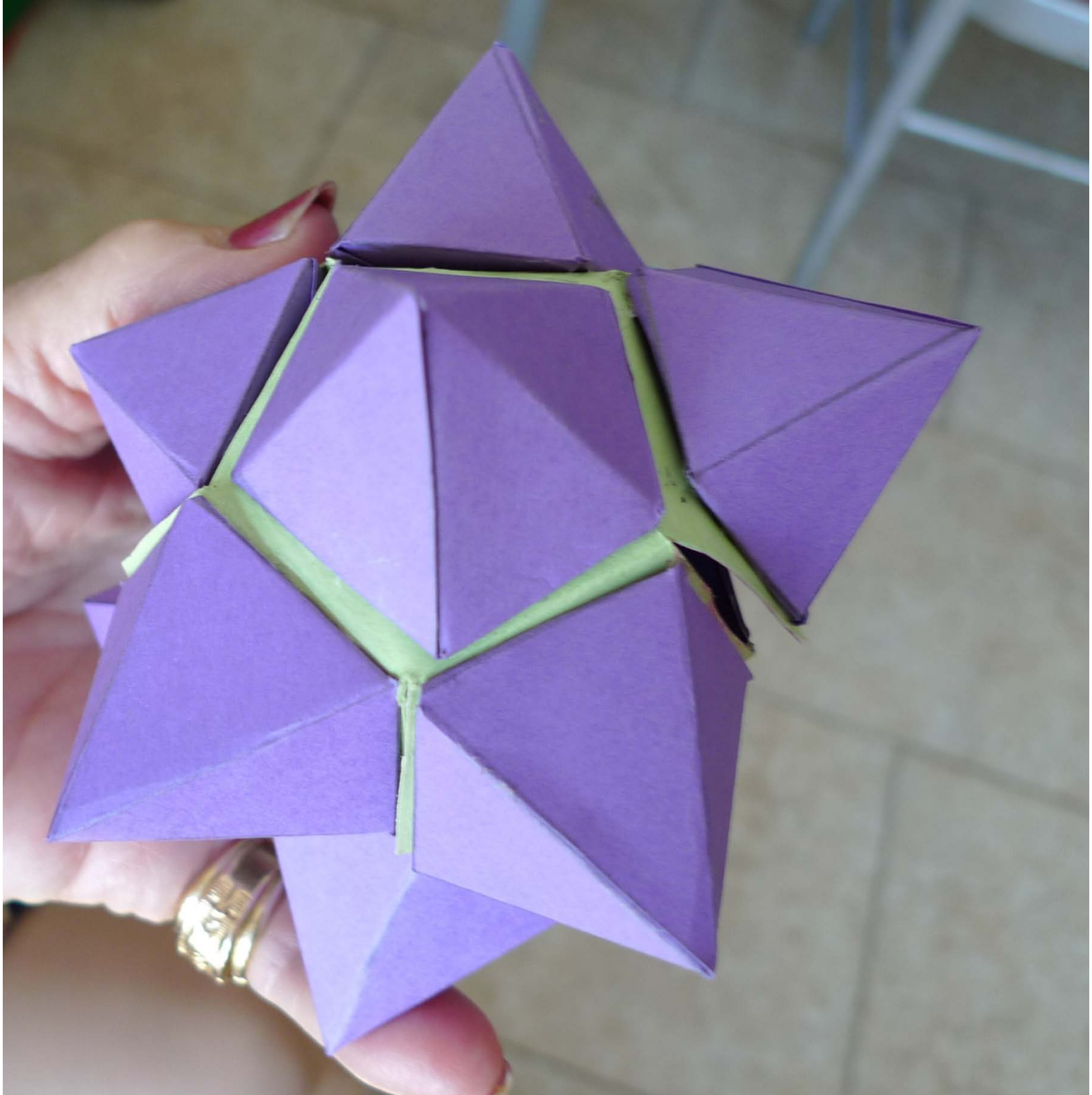

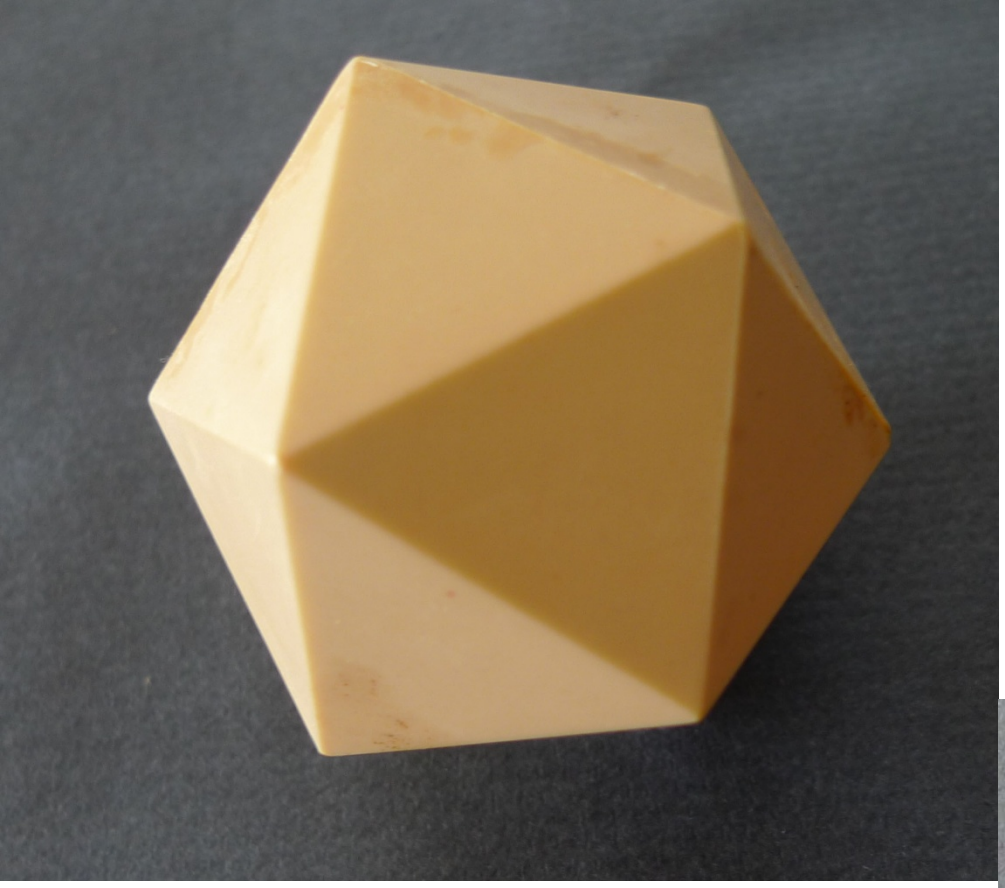

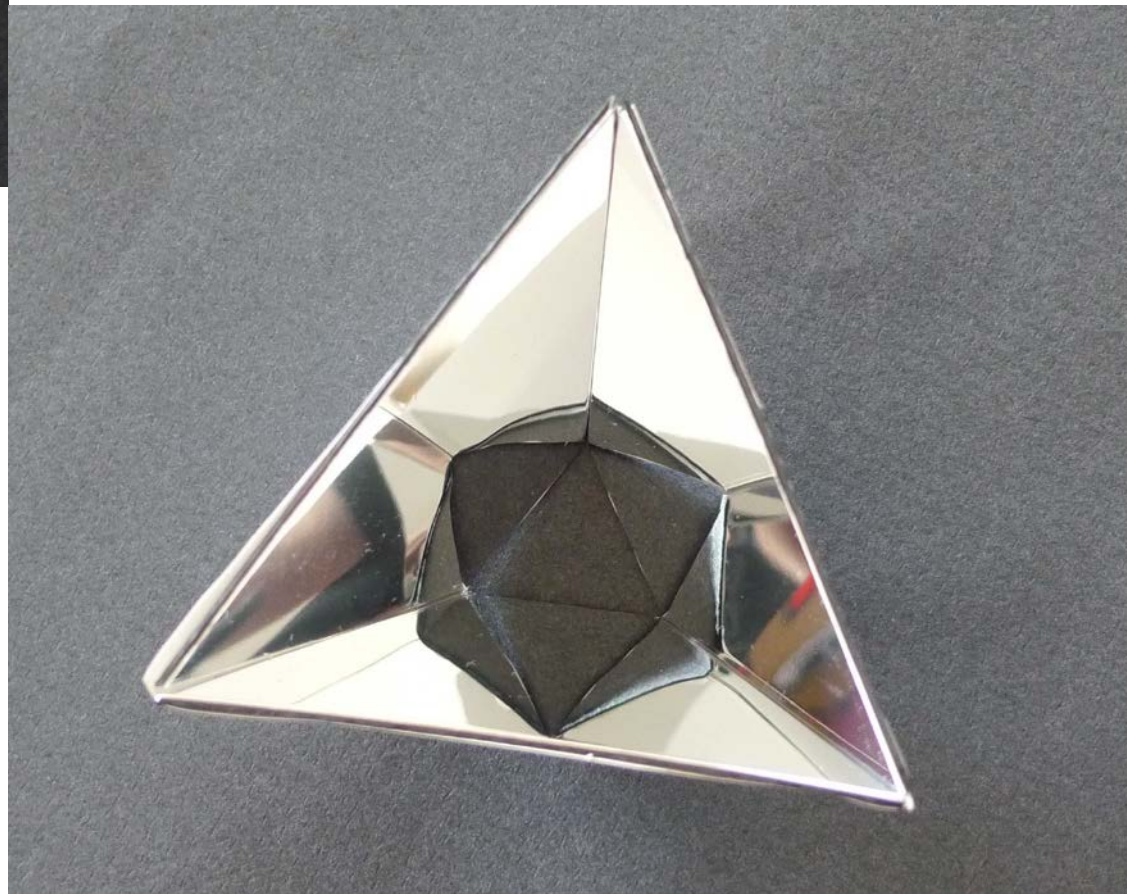

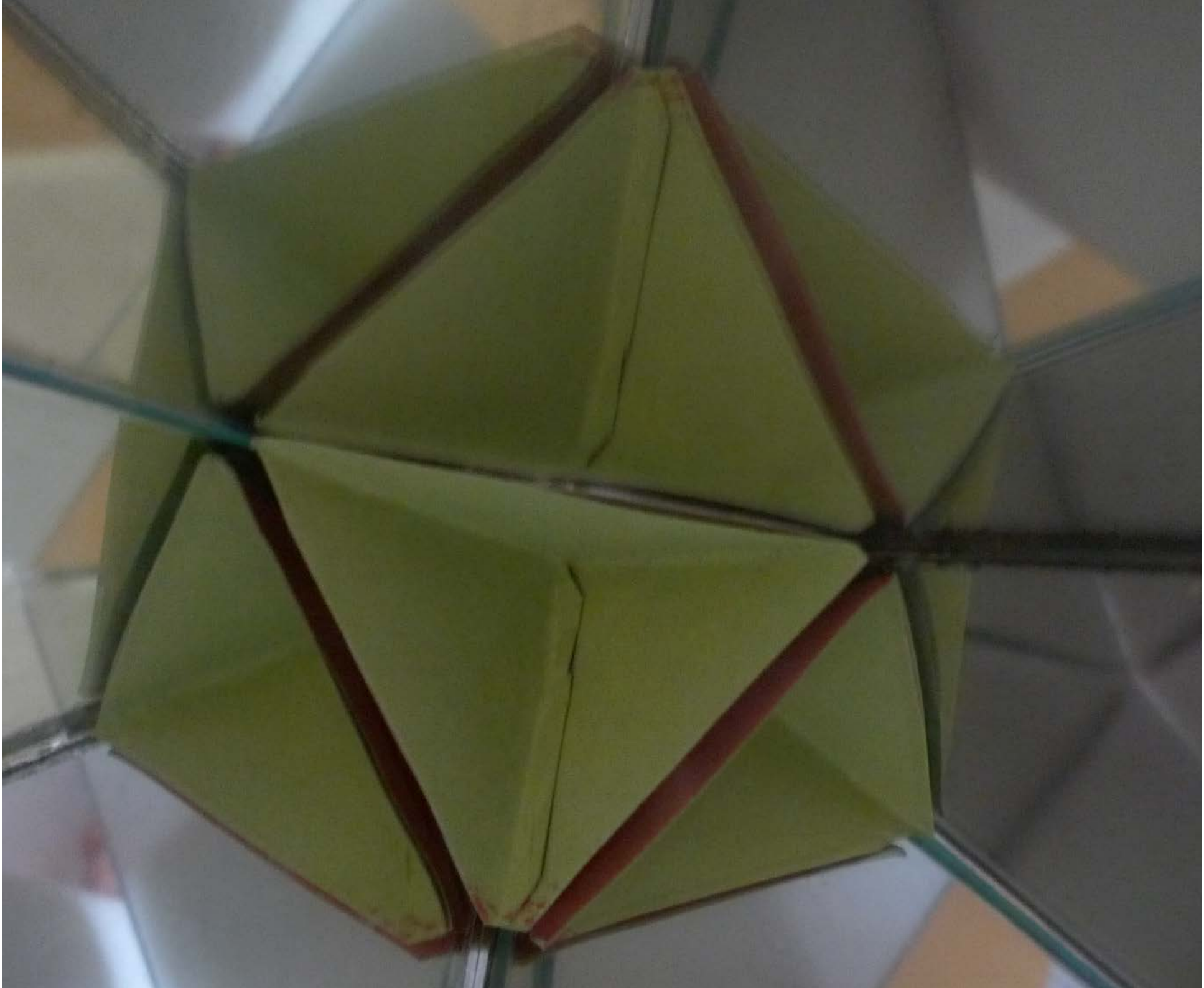

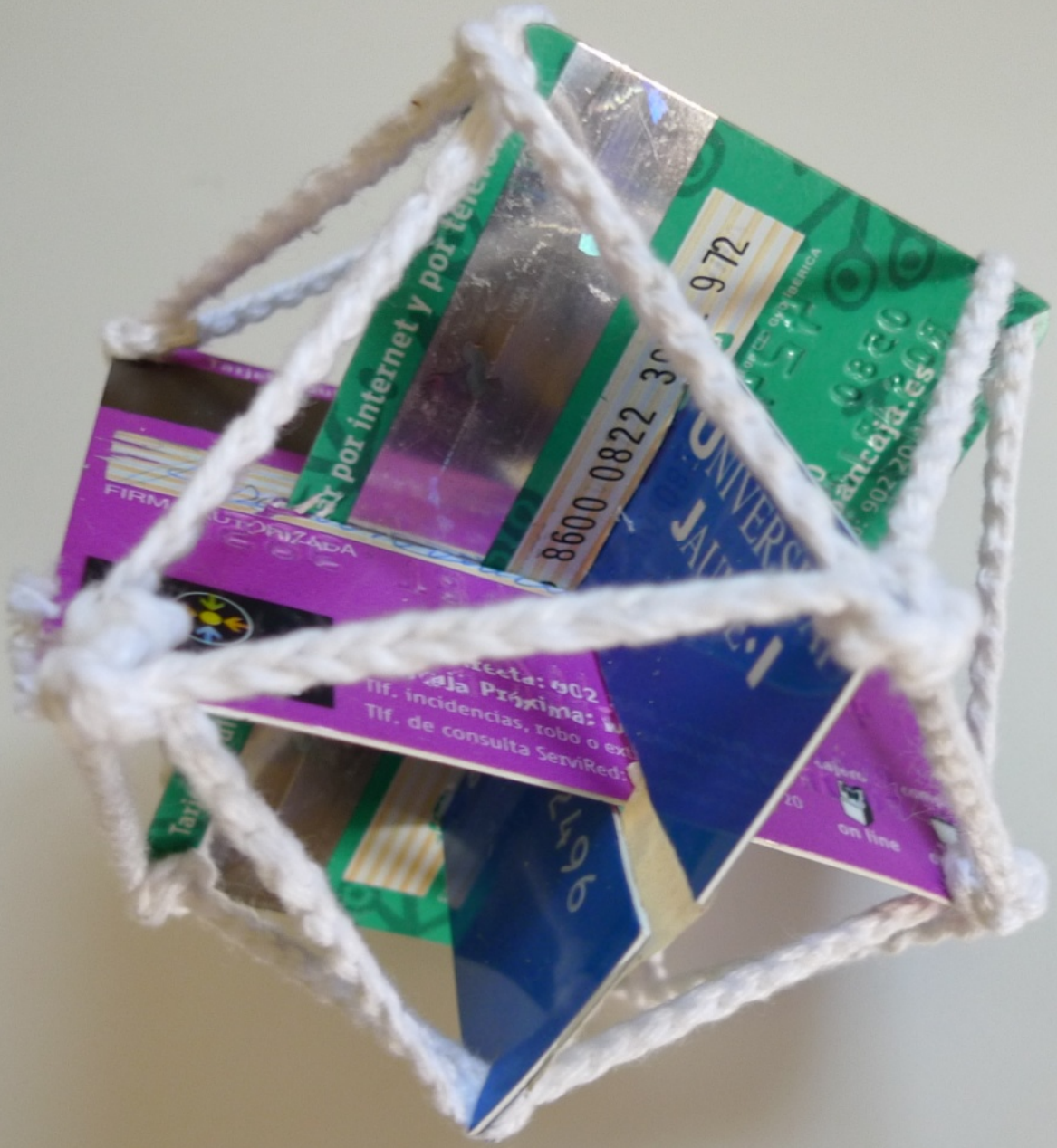
por internet y por
8600 0822 3
9 72
FIRM
Tlf. incidencias, robo o ex
Tlf. de consulta ServiRed:
on line

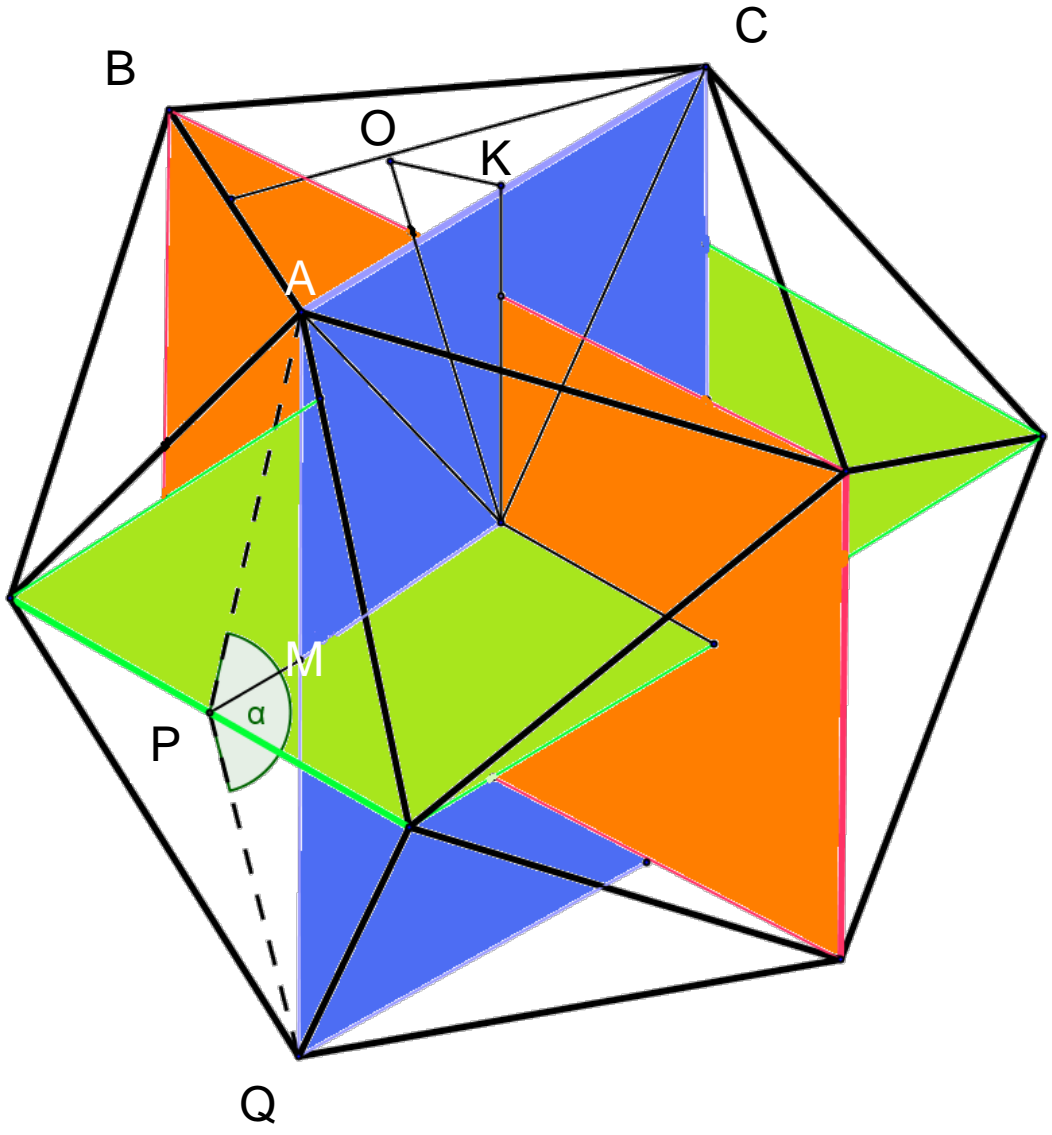

DIEDRO DEL ICOSAEDRO

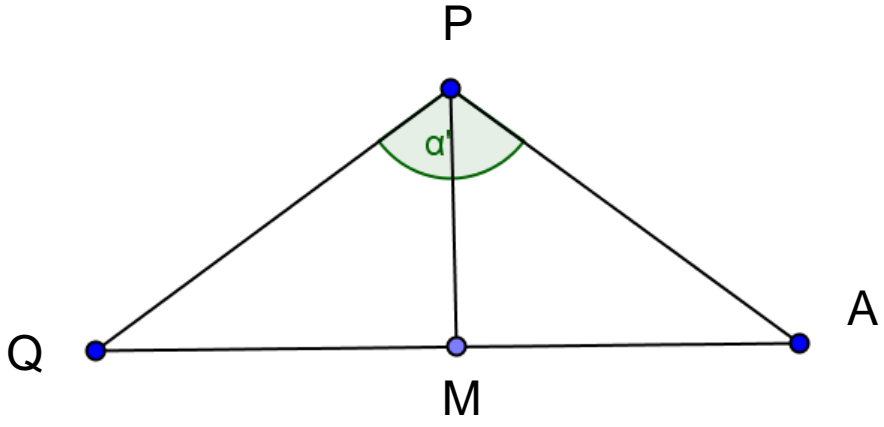

$AQ=\Phi$

$AP=\frac{\sqrt{3}}{2}$

$\operatorname{sen}(\frac{\alpha}{2})=\frac{\frac{\Phi}{2}}{\frac{\sqrt{3}}{2}}$

$\alpha=138^{\circ}\ 11'$

CARA DEL ESPEJO DODECAÉDRICO

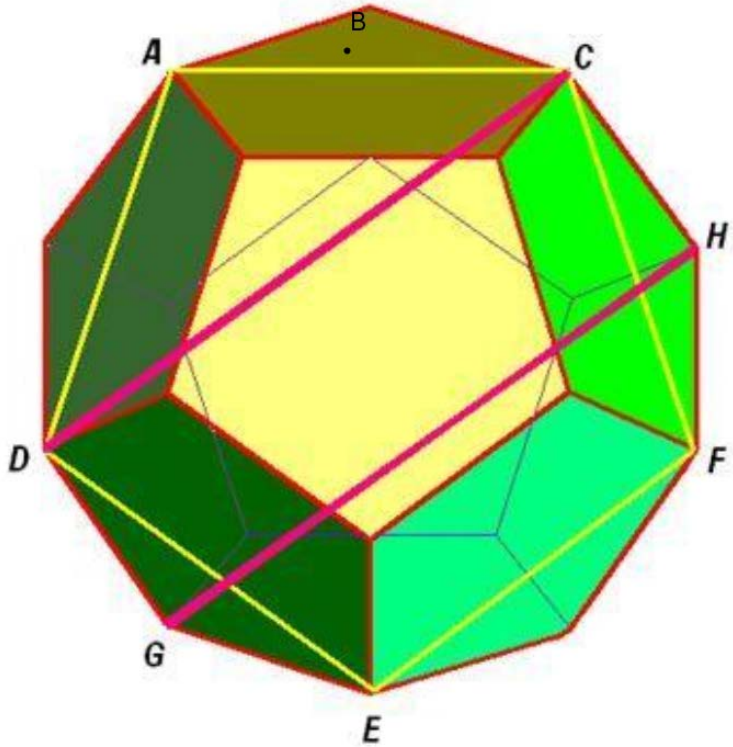

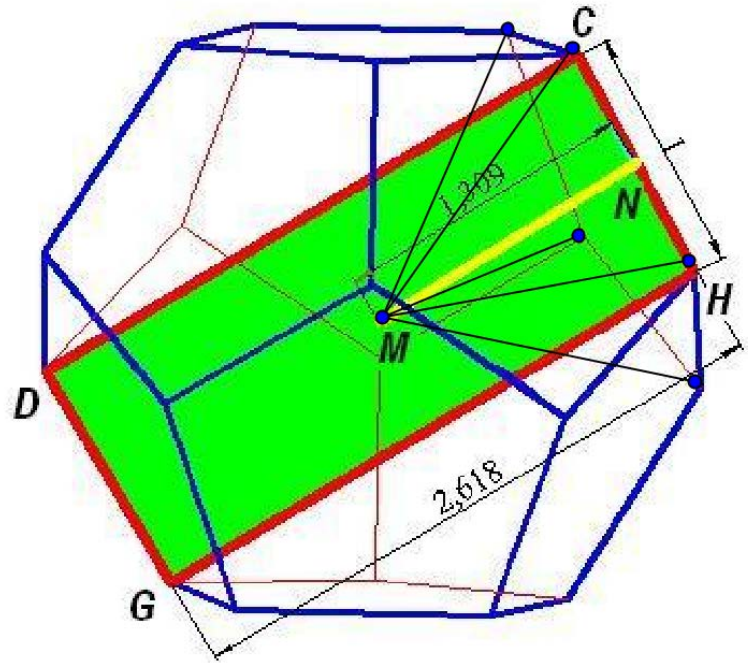

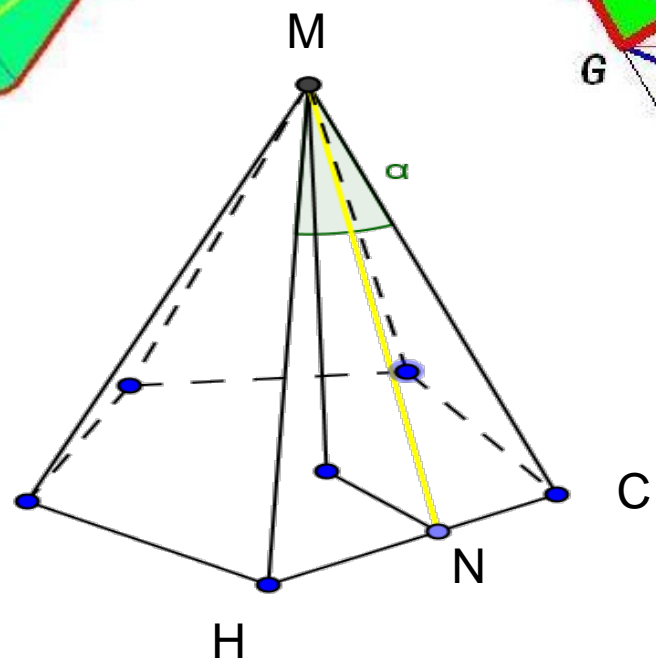

$$\frac{\overline{DC}}{\overline{AC}} = \frac{\overline{AC}}{\overline{AB}} = \Phi$$

$$\overline{DC} = \overline{AC}\Phi = \overline{AB}\Phi^2 = \Phi^2$$

para $\overline{AB} = 1$

$$\tan\left(\frac{\alpha}{2}\right) = \frac{\frac{1}{2}}{\frac{\Phi^2}{2}}$$

$\alpha = 41^{o}\ 49'$

VOLUMEN: 12* área pentágono*h

DIEDRO DEL DODECAEDRO

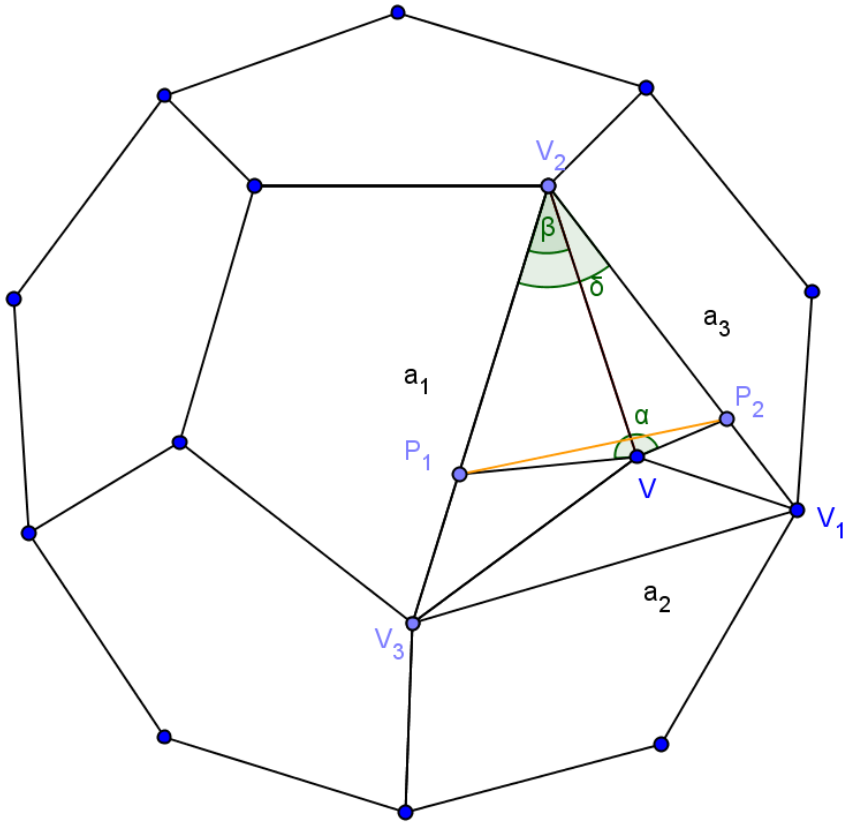

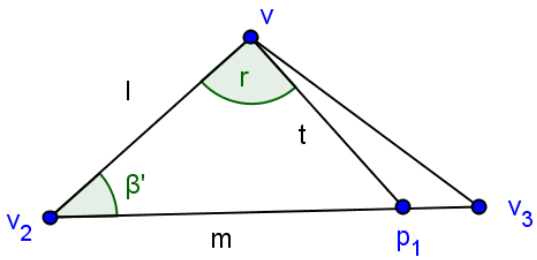

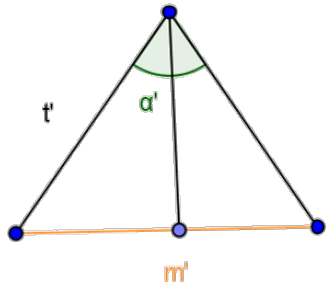

$$\tan(\beta)=\frac{t}{1}=t=\tan(36^{o})=0,726542528$$

$$\cos(\beta)=\frac{l}{m}=\frac{1}{m}$$

$$m=\frac{1}{\cos(\beta)}=\frac{1}{\cos(36)}=1,236067977$$

$$\overline{P_1P_2}=m=1,236067977$$

$$\operatorname{sen}\left(\frac{\alpha}{2}\right)=\frac{\frac{1,236067977}{2}}{0,726542528}=0,8506508084$$

$\alpha=116^{o}\ 34'$

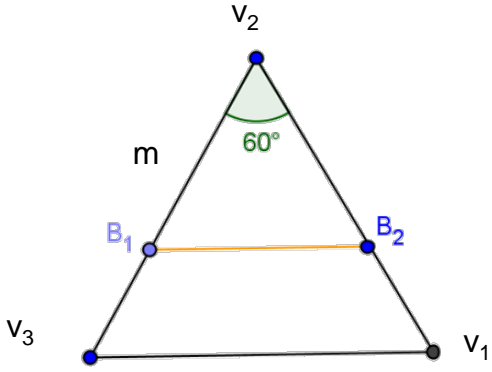

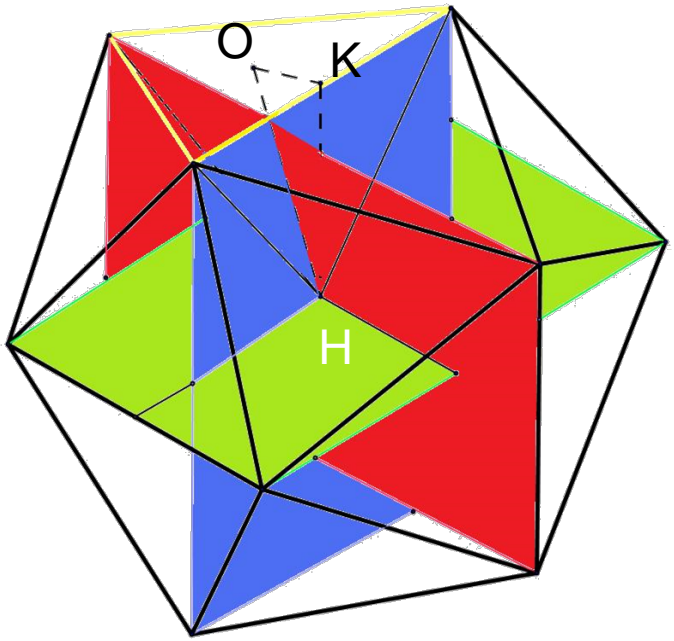

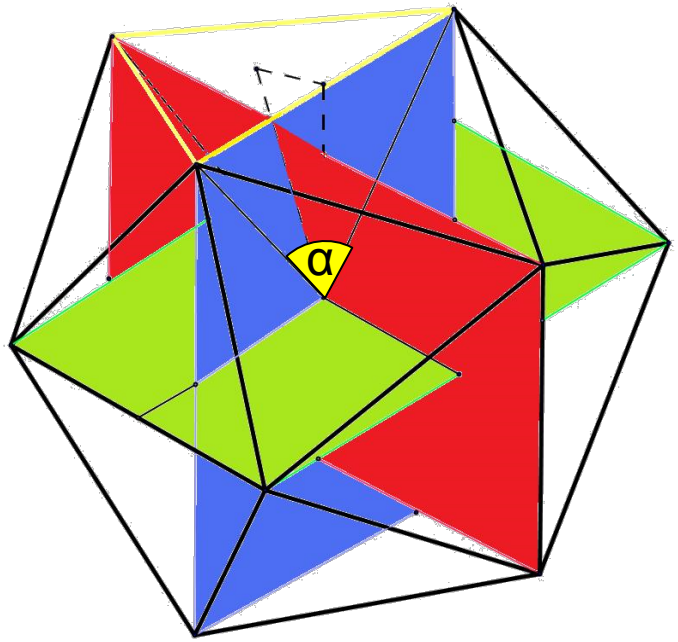

$r=90^{o}$

$\beta=36^{o}$

$l=1$

$\delta=60^{o}$

CARA DEL ESPEJO ICOSAÉDRICO

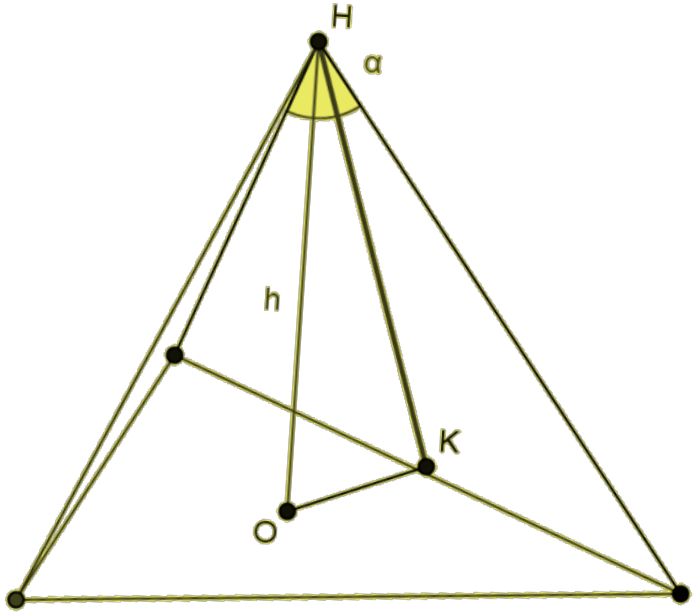

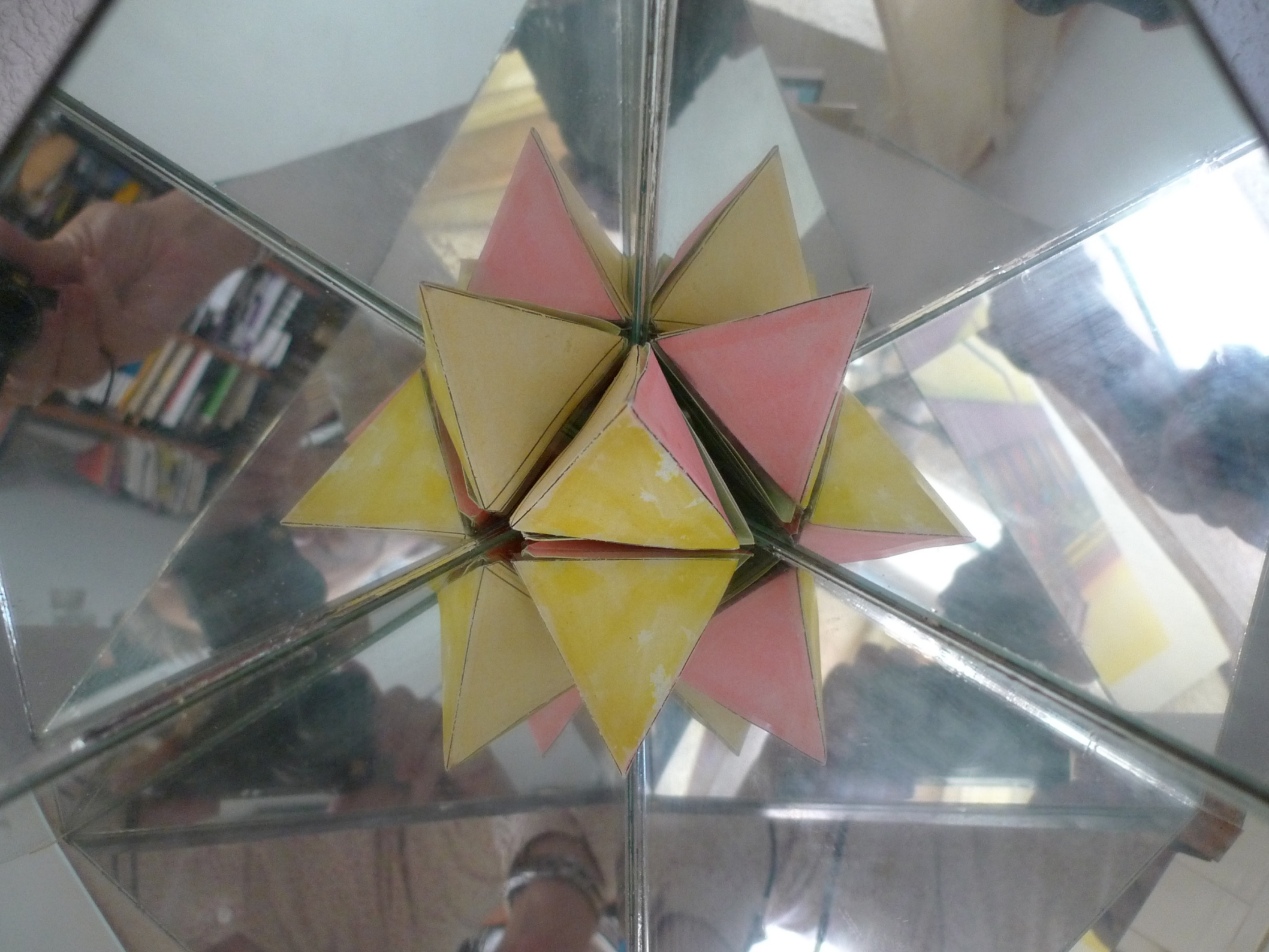

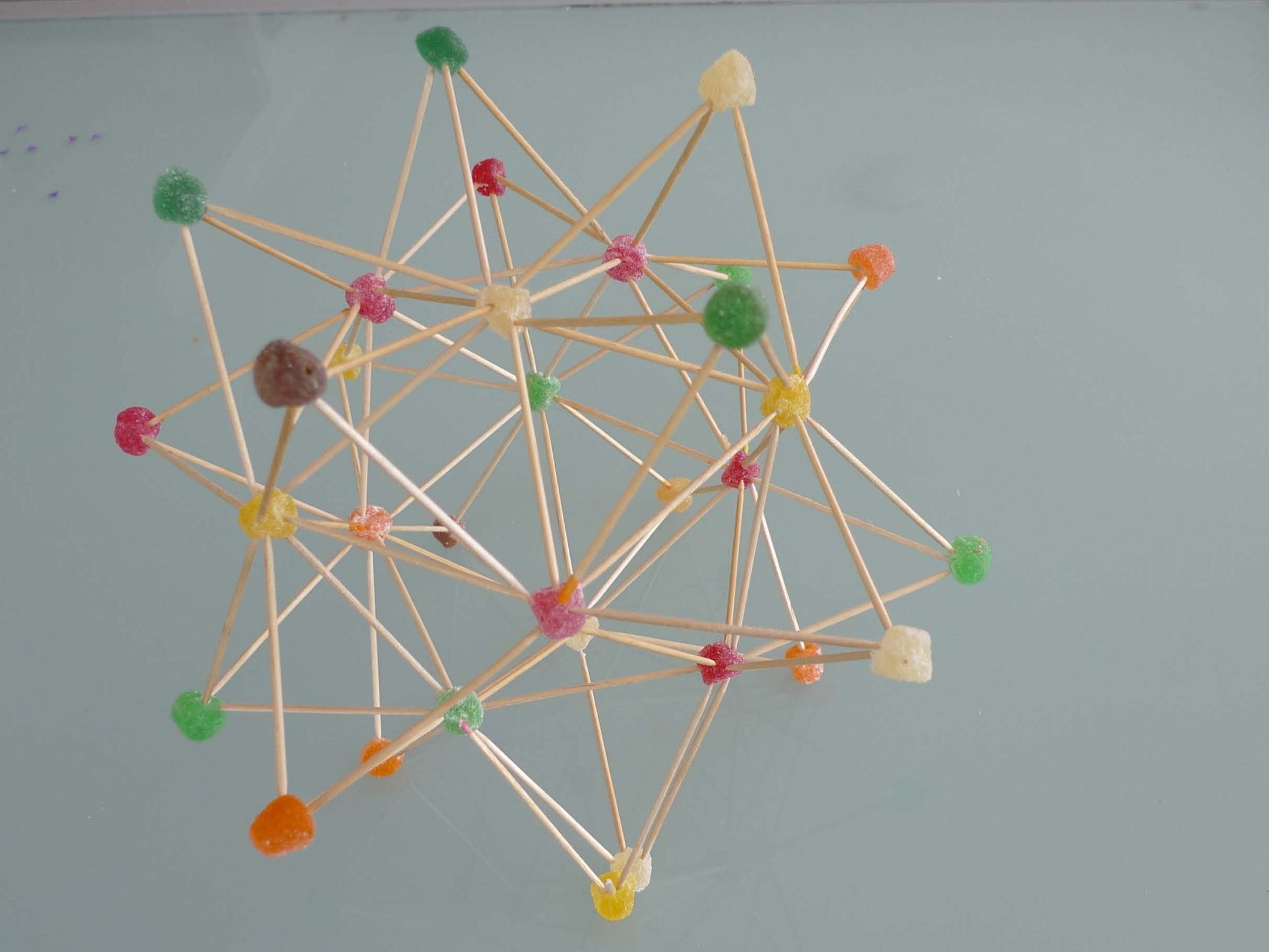

$$\tan\left(\frac{\alpha}{2}\right)=\frac{\frac{1}{2}}{\frac{\Phi}{2}}$$

α=63º26'α

VOLUMEN: 20*(1/3)base pirámide* h